Problems of the Day 2020

Day 10

1 Here are some digit cards.

1	4	5

Mary makes a 2-digit number using two of the cards.

How many different numbers can she make?

2 Complete the number sentences.

$60 + \square = 79$

$15 + 12 = 12 + \square$

3

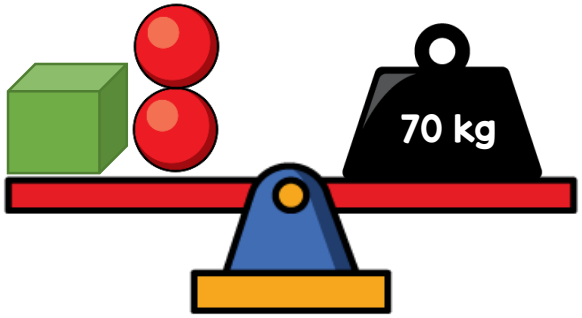

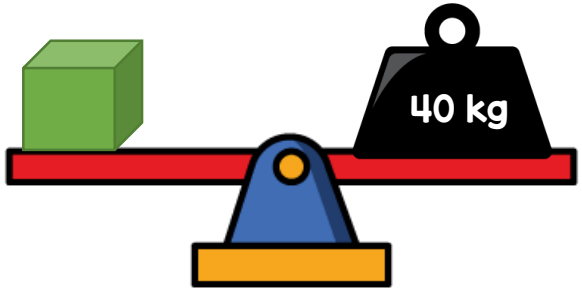

Tom balances some scales.

What is the mass of the sphere?

White Rose Maths

Problems of the Day 2020

Day 10

1 Here are some digit cards.

1	4	5	9

Find the 4-digit number that is closest to 5,000

You may use each card only once.

2 Complete the number sentences.

$65 + \square = 79$

$83 + 28 = 82 + \square$

3

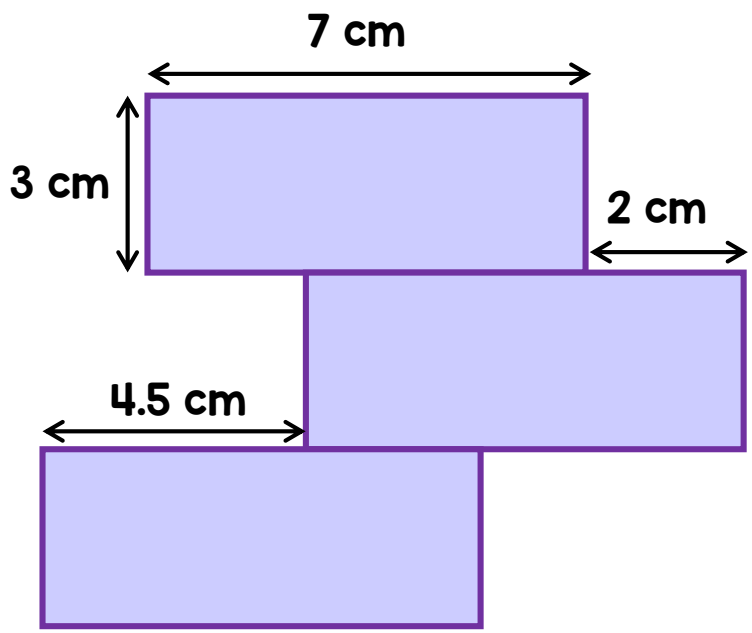

Three identical rectangles are arranged to make a shape.

What is the perimeter of the shape?

White Rose Maths