https://vimeo.com/464967055

ADD 2-DIGIT AND 3-DIGIT NUMBERS – CROSSING 10 OR 100

White Rose Maths

GET READY

White Rose Maths

Complete the calculations

1) $5 + 5 + 2 =$ $6 + 4 + 3 =$

$5 + 7 =$ $6 + 7 =$

2) $30 + 70 + 10 =$ $80 + 20 + 50 =$

$30 + 80 =$ $80 + 70 =$

3)

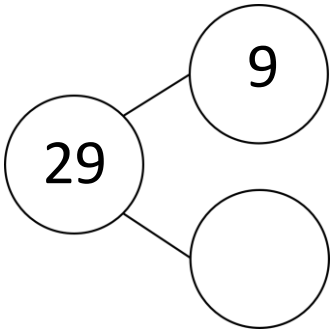

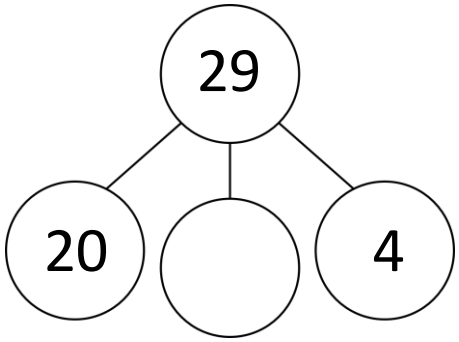

Complete the part-whole models

Complete the calculations

1) $5 + 5 + 2 = 12$ $6 + 4 + 3 = 13$

$5 + 7 = 12$ $6 + 7 = 13$

2) $30 + 70 + 10 = 110$ $80 + 20 + 50 = 150$

$30 + 80 = 110$ $80 + 70 = 150$

3)

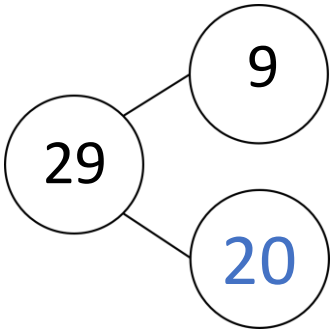

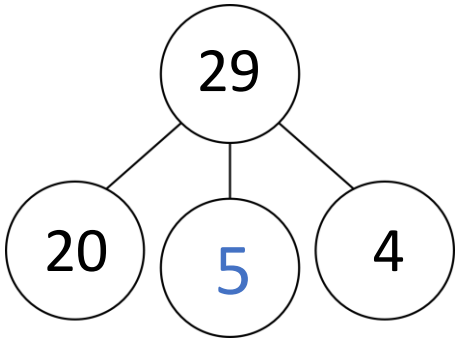

Complete the part-whole models

LET'S LEARN

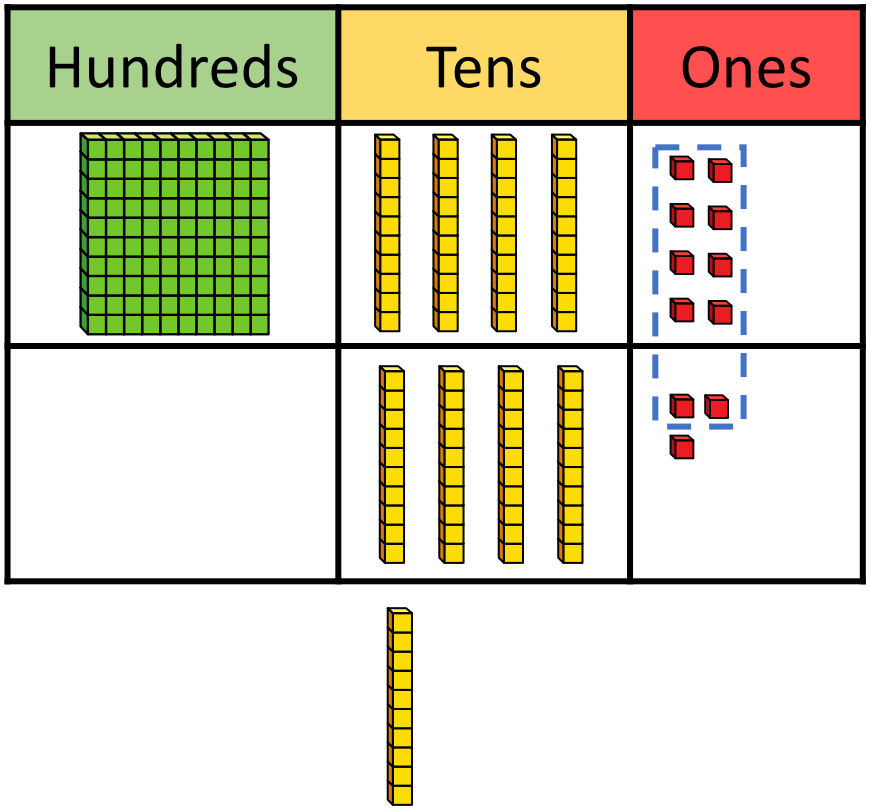

+

H	T	O
1	4	8
	4	3
1	9	1

1

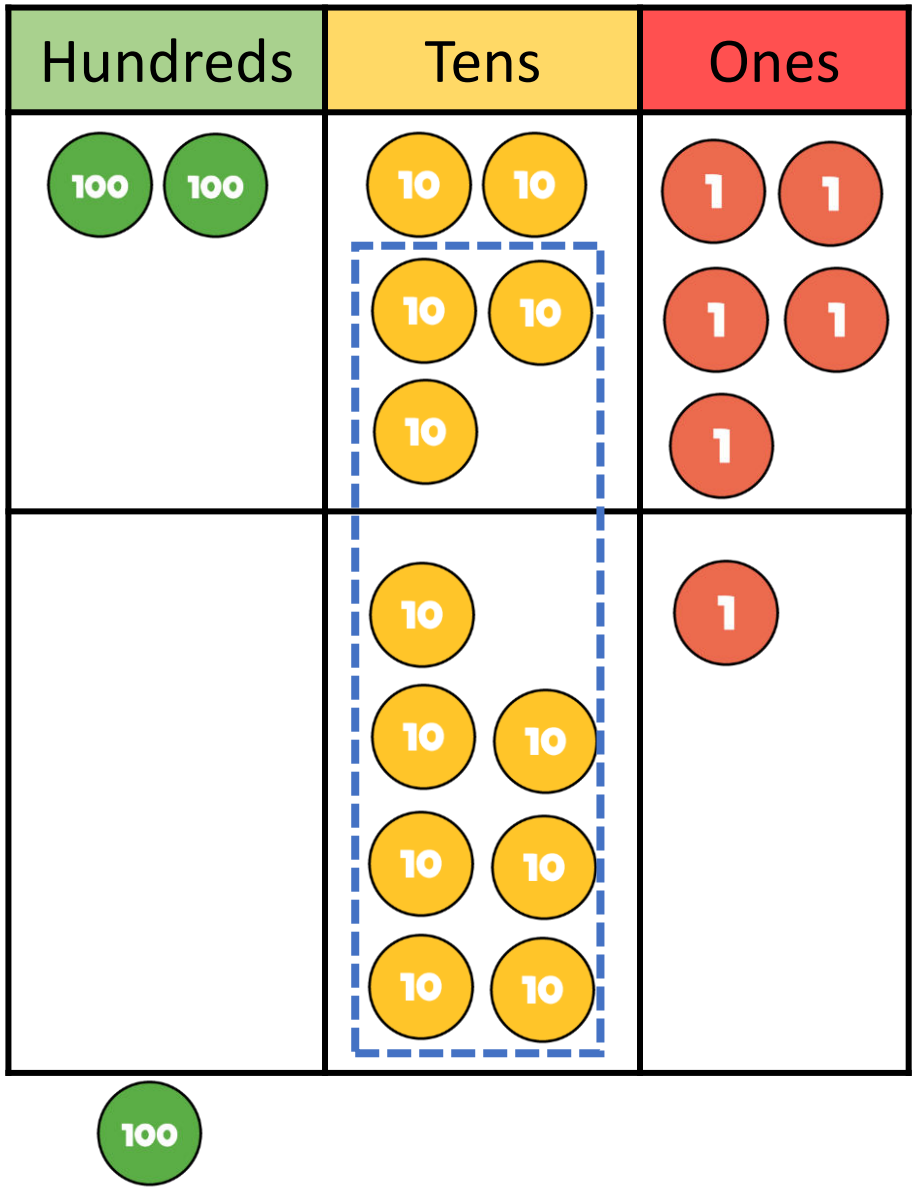

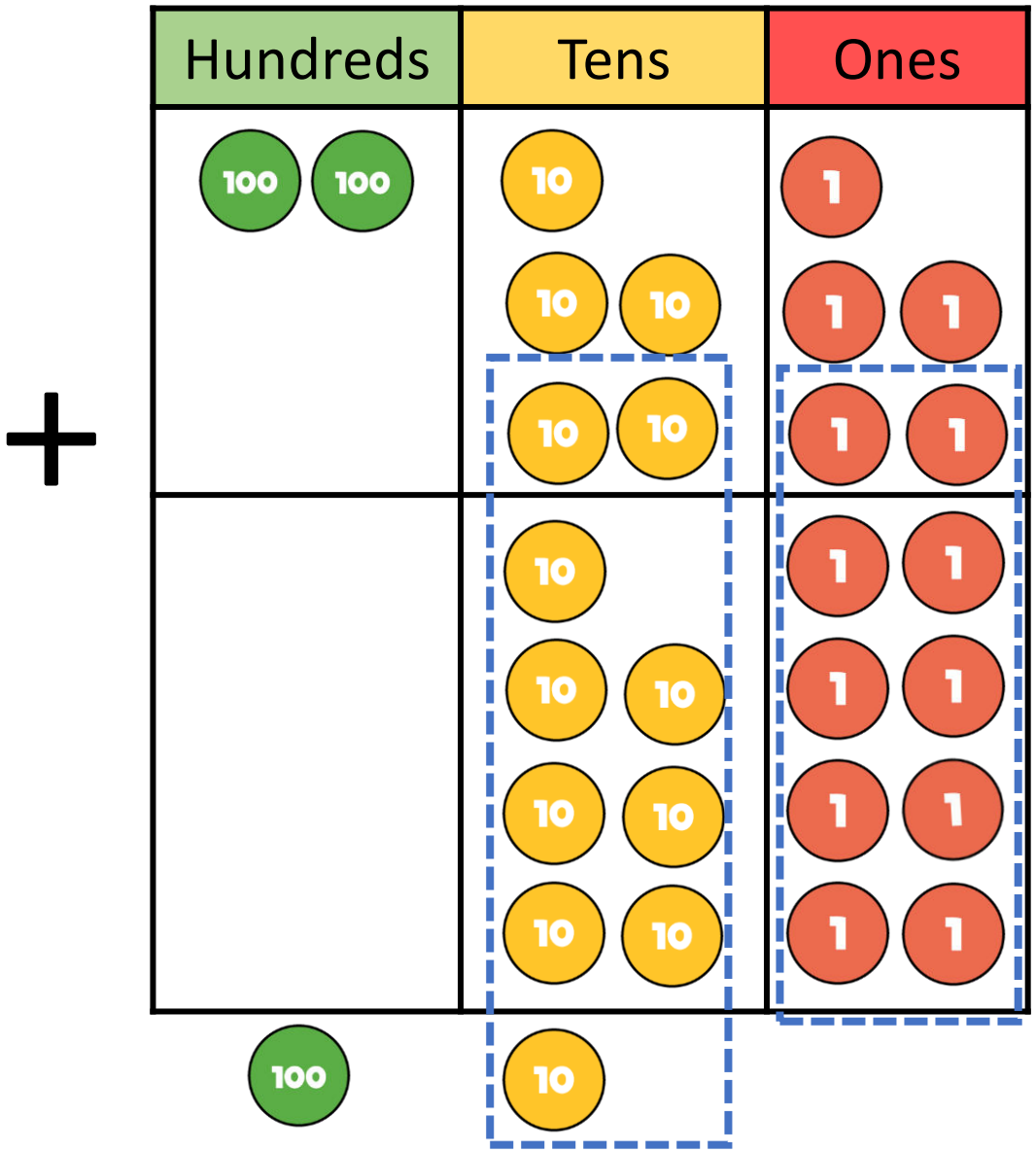

	H	T	O
	2	5	5
+		7	1
	3	2	6
	1		

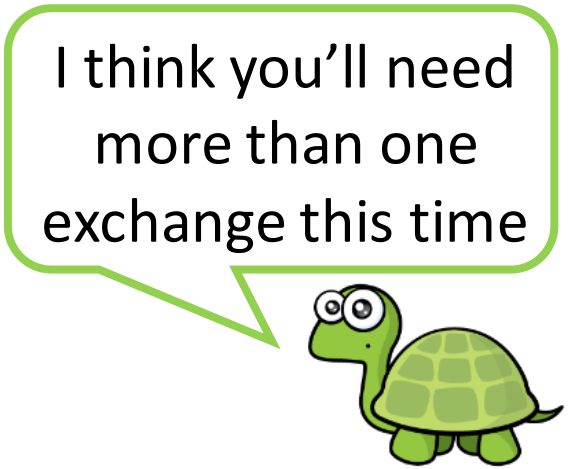

	H	T	O
	2	5	5
+		7	8
	3	3	3
	1	1	

Have a think

	H	T	O
	5	6	2
+		6	5
	6	2	7
	1		

	H	T	O
	4	8	2
+		1	8
	5	0	0
	1	1	

YOUR TURN

Have a go at questions 1 – 6 on the worksheet

What calculation is Ron doing?

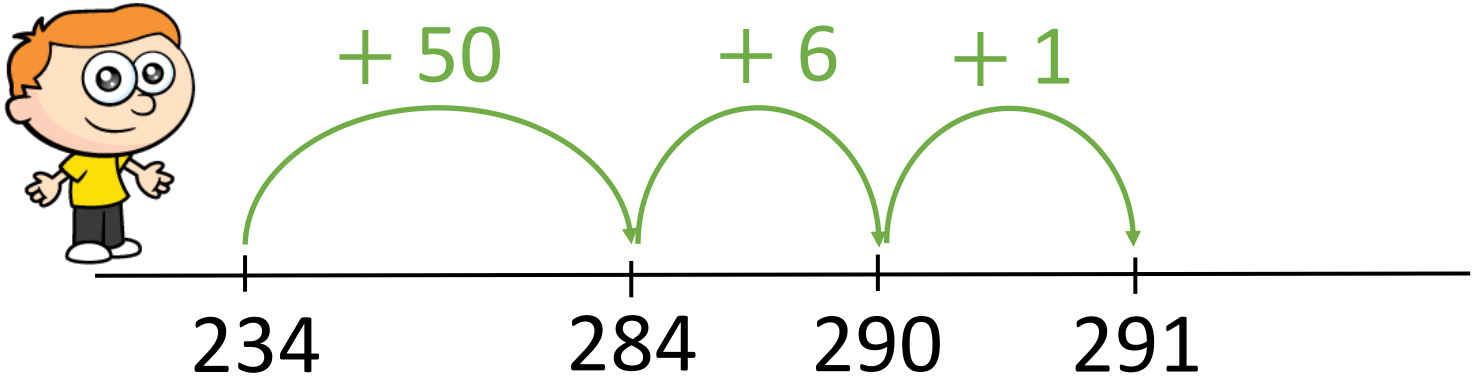

$$234 + 57 = 291$$

$168 + 29 = 197$

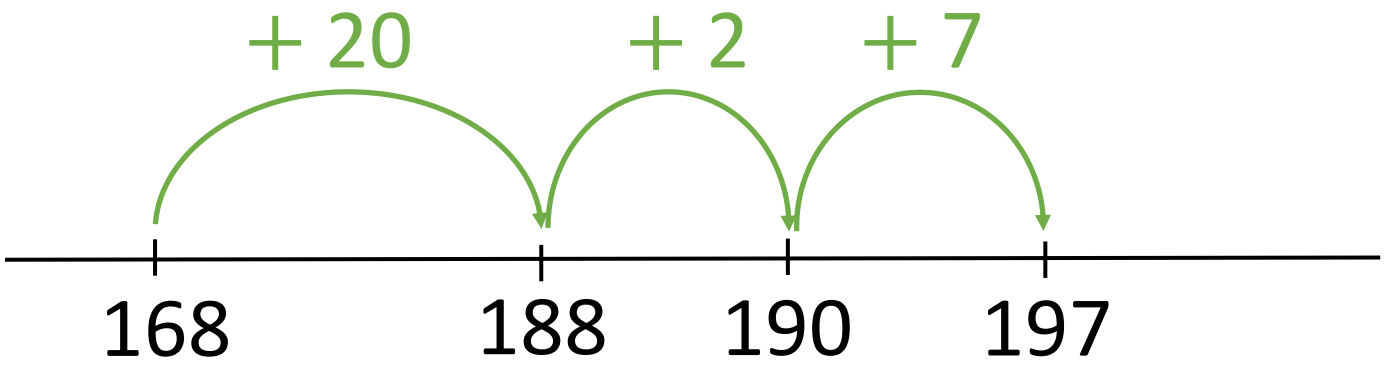

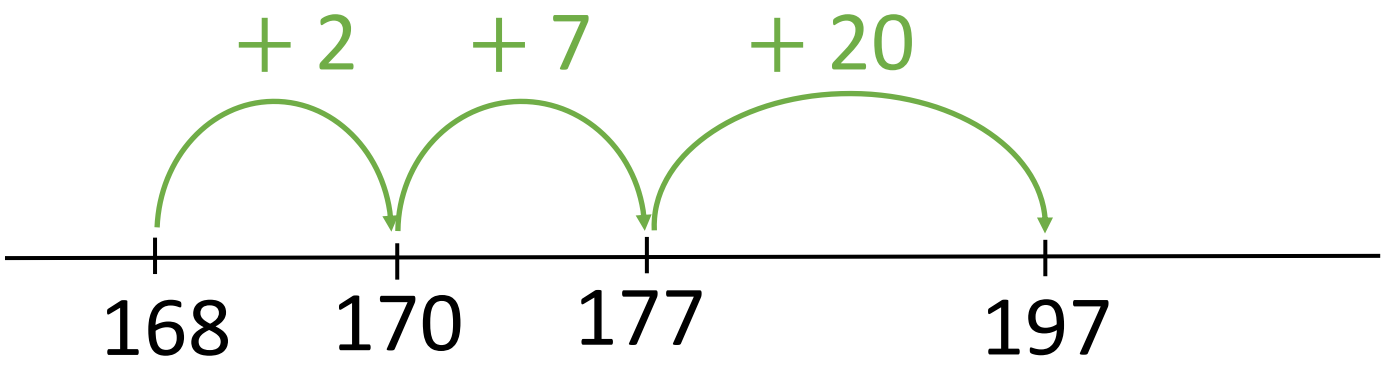

$168 + 42 = 210$

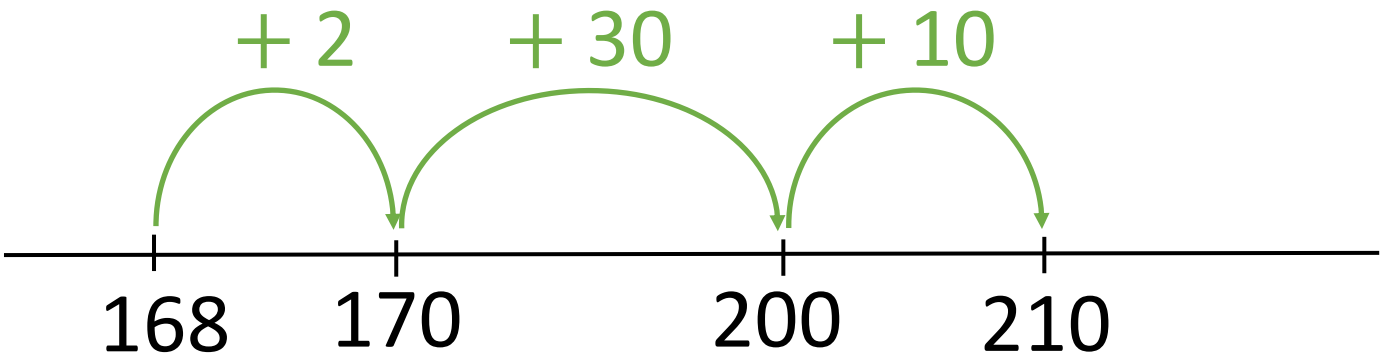

YOUR TURN

Have a go at the rest of the questions on the worksheet