ESTIMATE ANSWERS TO CALCULATIONS

White Rose Maths

GET READY

White Rose Maths

1) Complete the calculations.

$300 + 100 =$ $500 - 200 =$

$400 + 50 =$ $800 - 50 =$

2) Circle the correct answer.

599 is very close to	500	600
803 is very close to	800	900

3) What is the total of $100 + 300 + 50 + 200$?

1) Complete the calculations.

$300 + 100 = 400$ $500 - 200 = 300$

$400 + 50 = 450$ $800 - 50 = 750$

2) Circle the correct answer.

599 is very close to 500 600

803 is very close to 800 900

3) What is the total of $100 + 300 + 50 + 200$?

650

LET'S LEARN

Estimate

To give an approximate answer

Check what an answer should be close to

To see approximately how many we have or need

High Street School has 119 pupils.
Main Road School has 486 pupils.
Estimate how many pupils there are in total.

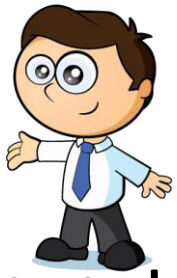

119 is close to 100

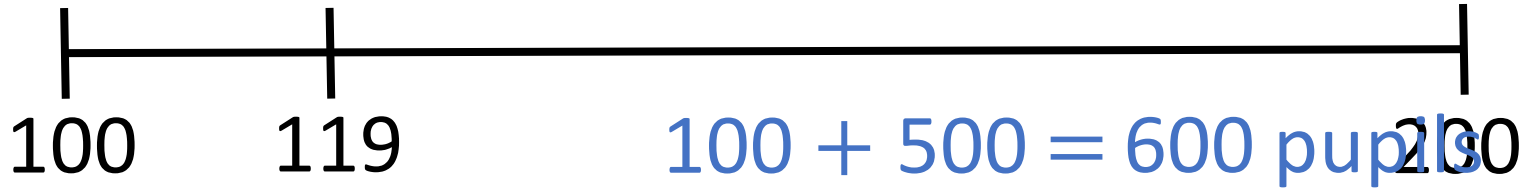

$100 + 500 = 600$ pupils

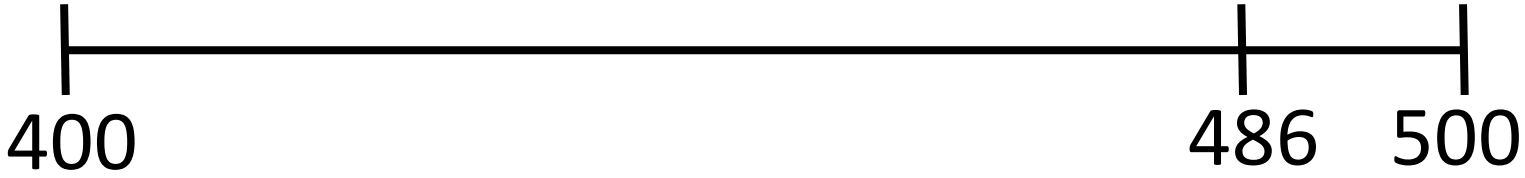

486 is close to 500

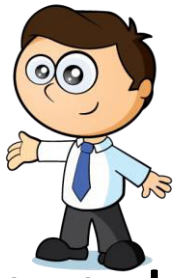

High Street School has 119 pupils.
Main Road School has 486 pupils.
Estimate how many pupils there are in total.

$100 + 500 = 600$ pupils

There are approximately 600 pupils

	H	T	O
	1	1	9
+	4	8	6
	6	0	5
	1	1	

$604 + 38 =$

$600 + 40 = 640$

$307 - 93 =$

$300 - 100 = 200$

Have a think

Mr Brown saves some money each week.

Week 1	Week 2	Week 3	Week 4
£181	£291	£254	£93

£200 £300 £250 £100

Mr Brown needs to pay £700 for his holiday.
Has he saved enough?

£850 Yes, he has saved enough.

Two classes are going on a school trip.
In Class 2 there are 32 pupils.
In Class 3 there are 31 pupils.
One coach holds 60 pupils.

Jack says,

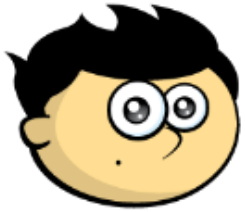

One coach will have enough seats because 32 + 31 is approximately 30 + 30 which is 60

Is Jack correct? Explain why.

Have a think

32 = more than 30
31 = more than 30
So 32 + 31 = more than 60

	H	T	O
	5	4	7
−	2	2	
	3	2	7

	H	T	O
	5	4	7
−		2	2
	5	2	5

k

$$550 - 20 = 530$$

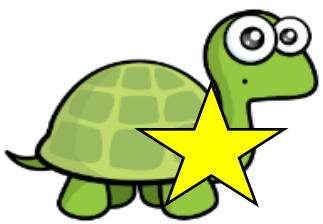

That can't be right. The answer should be more than 500

YOUR TURN

Have a go at the questions on the worksheet