COUNT IN 3s

GET READY

White Rose Maths

To say these numbers should I count in 2s, 5s, or 10s?

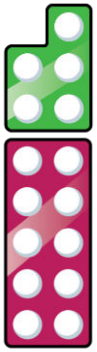

15

40

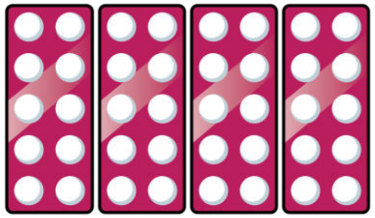

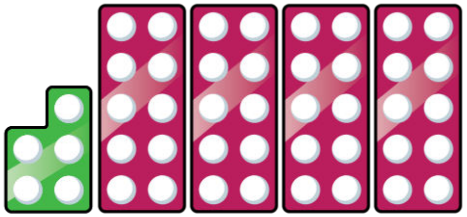

45

55

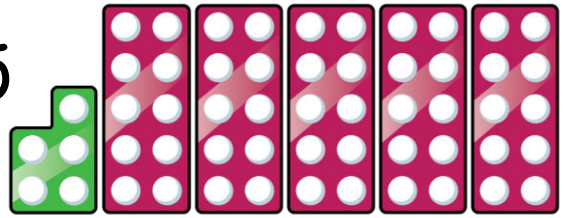

To say these numbers should I count in 2s, 5s, or 10s?

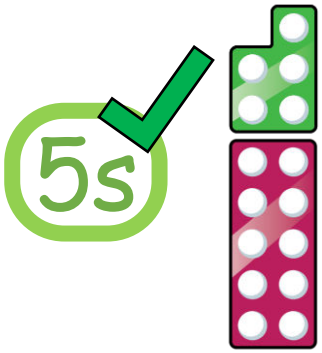

5s

15

40

2s or 10s

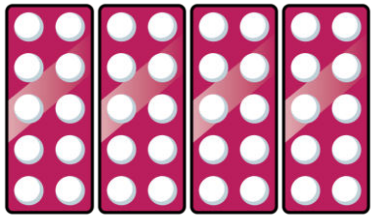

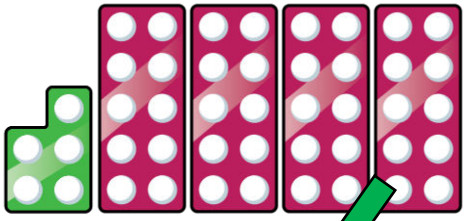

45

5s

55

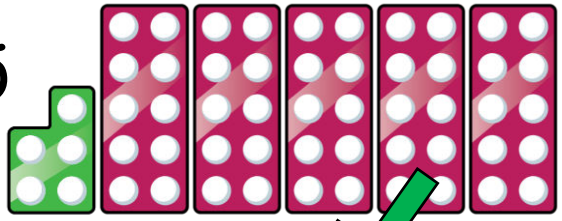

5s

LET'S LEARN

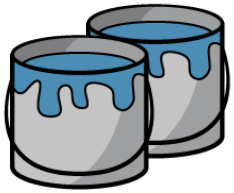

Have a think

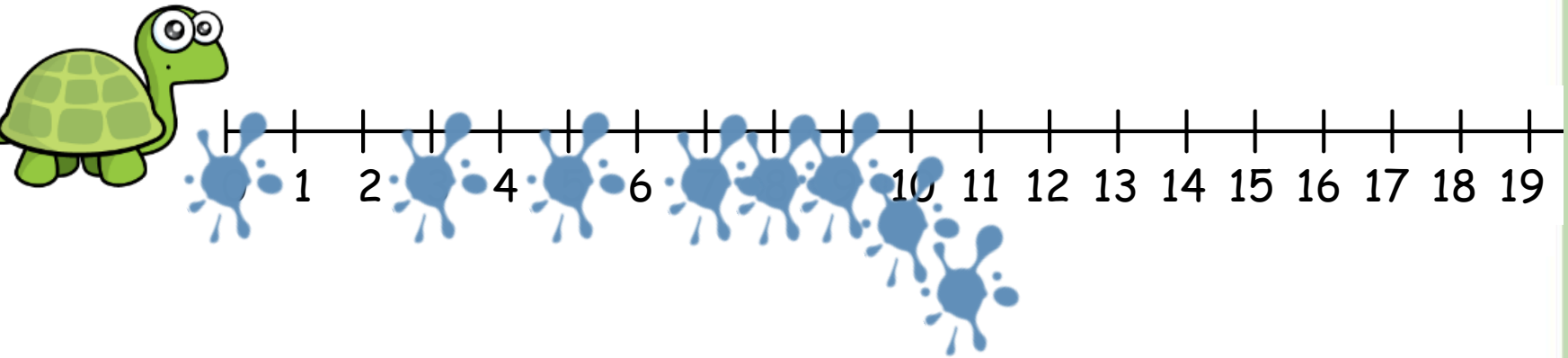

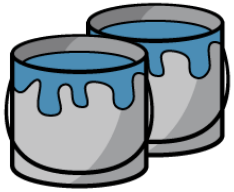

Have a think

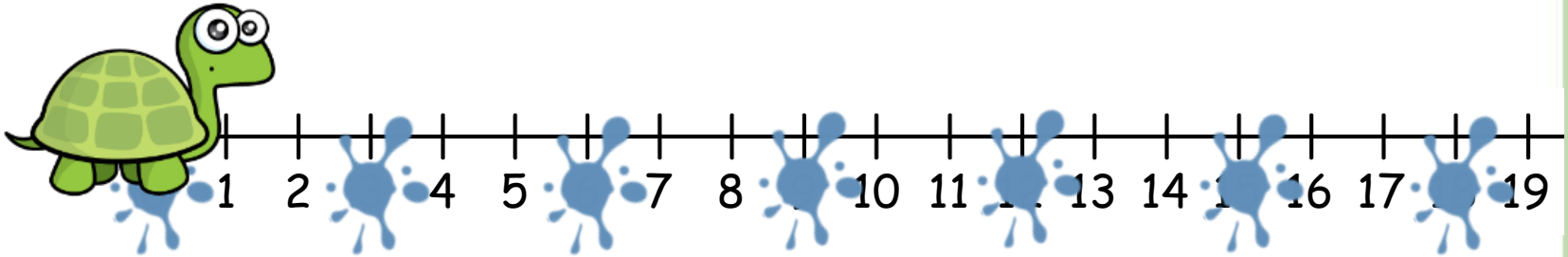

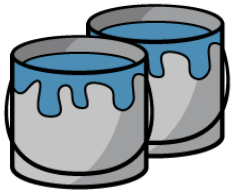

1	2		4	5		7	8		10
11		13	14		16	17		19	20
	22	23		25	26		28	29	
31	32		34	35		37	38		40
41		43	44		46	47		49	50

Have a think

YOUR TURN

Have a go at questions 1 - 3 on the worksheet

White Rose Maths

0 even
3 odd
6 even
9 odd
12 even
15 odd

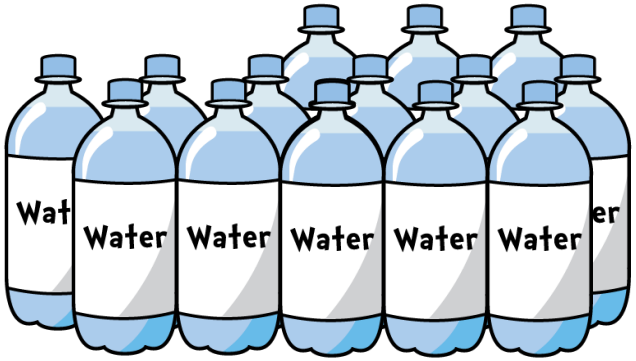

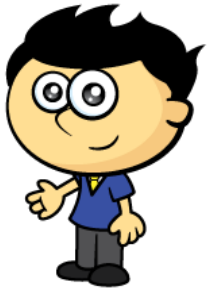

Have a think

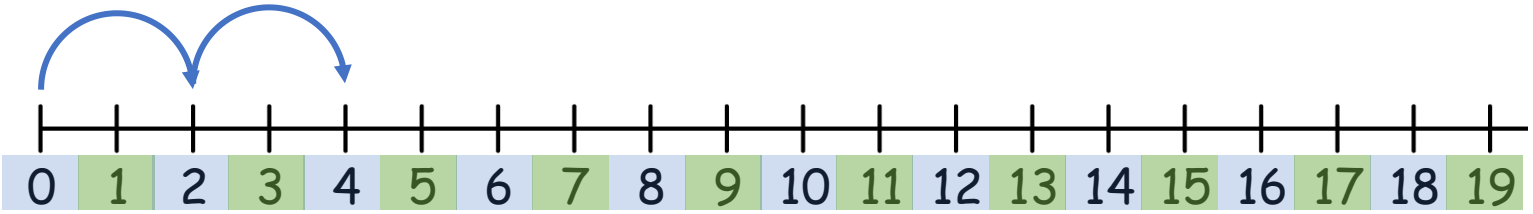

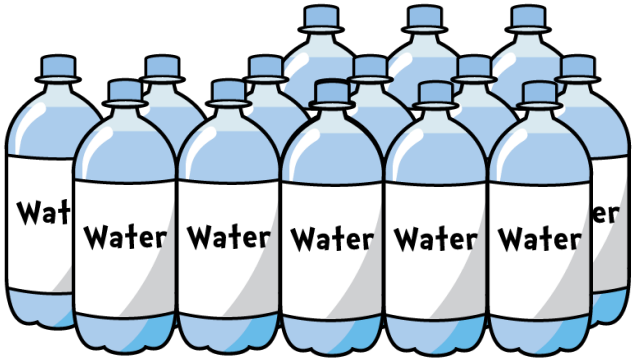
Wat
Water
Water
Water
Water
Water
er

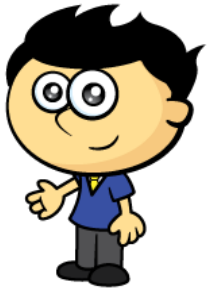

Have a think

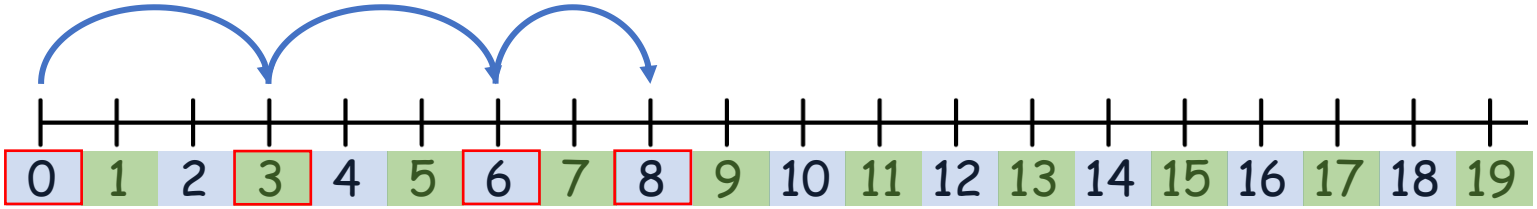
0 1 2 3 4 5 6 7 8 9 10 11 12 13 14 15 16 17 18 19

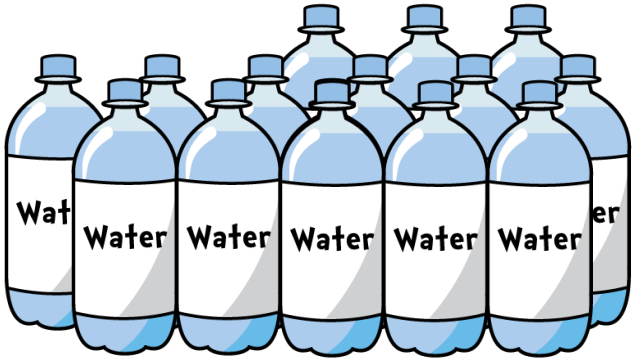
Wat
Water
Water
Water
Water
Water
er

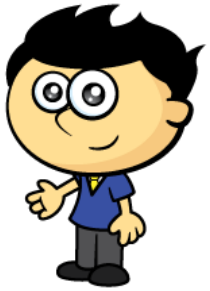

Have a think

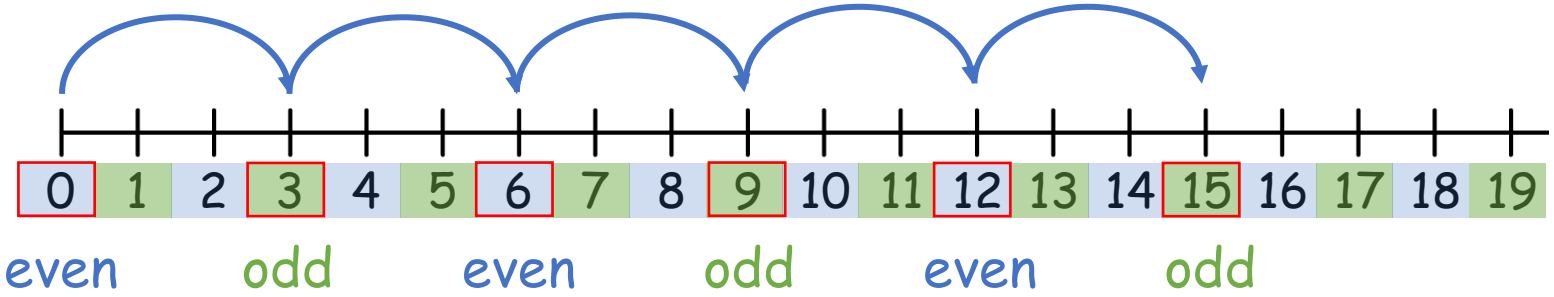
0 1 2 3 4 5 6 7 8 9 10 11 12 13 14 15 16 17 18 19
even
odd
even
odd
even
odd

1	2	3	4	5	6	7	8	9	10
11	12	13	14	15	16	17	18	19	20
21	22	23	24	25	26	27	28	29	30

1	2	3	4	5	6	7	8	9	10
11	12	13	14	15	16	17	18	19	20
21	22	23	24	25	26	27	28	29	30

1	2	3	4	5	6	7	8	9	10
11	12	13	14	15	16	17	18	19	20
21	22	23	24	25	26	27	28	29	30

1	2	3	4	5	6	7	8	9	10
11	12	13	14	15	16	17	18	19	20
21	22	23	24	25	26	27	28	29	30

YOUR TURN

Have a go at the rest of the worksheet

White Rose Maths