COMPARE NUMBER SENTENCES

White Rose Maths

GET READY

White Rose Maths

Can you put these inequality symbols in the correct places?

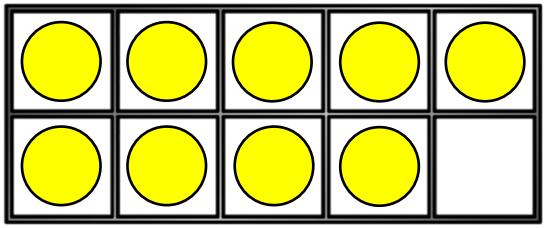

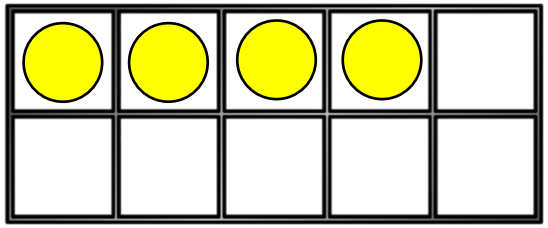

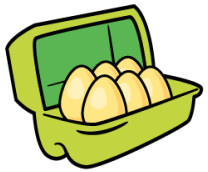

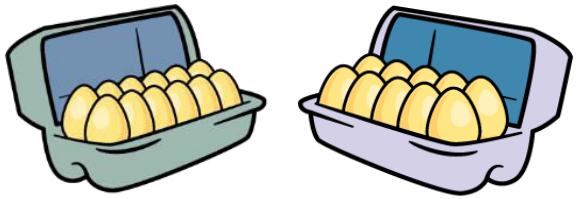

Less than $<$

Greater than $>$

Equal to $=$

$40 + 5$ ◯ 45

Can you put these inequality symbols in the correct places?

Less than $<$

Greater than $>$

Equal to $=$

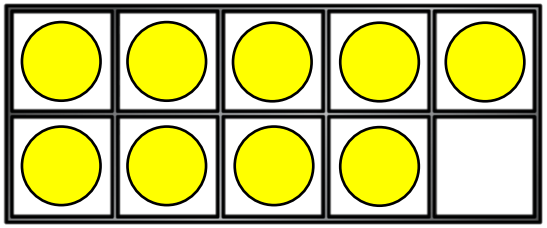

$>$

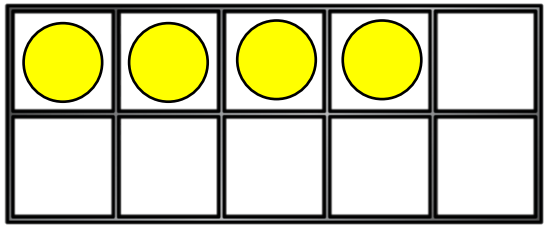

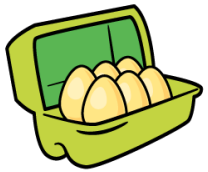

$<$

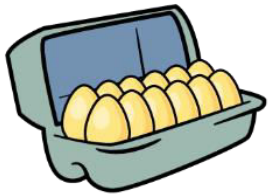

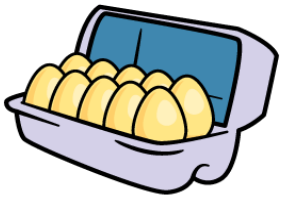

$40 + 5$ $=$ 45

LET'S LEARN

How many insects do they see?

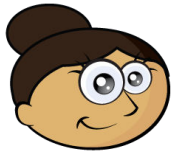

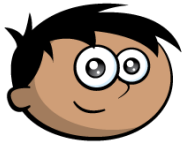

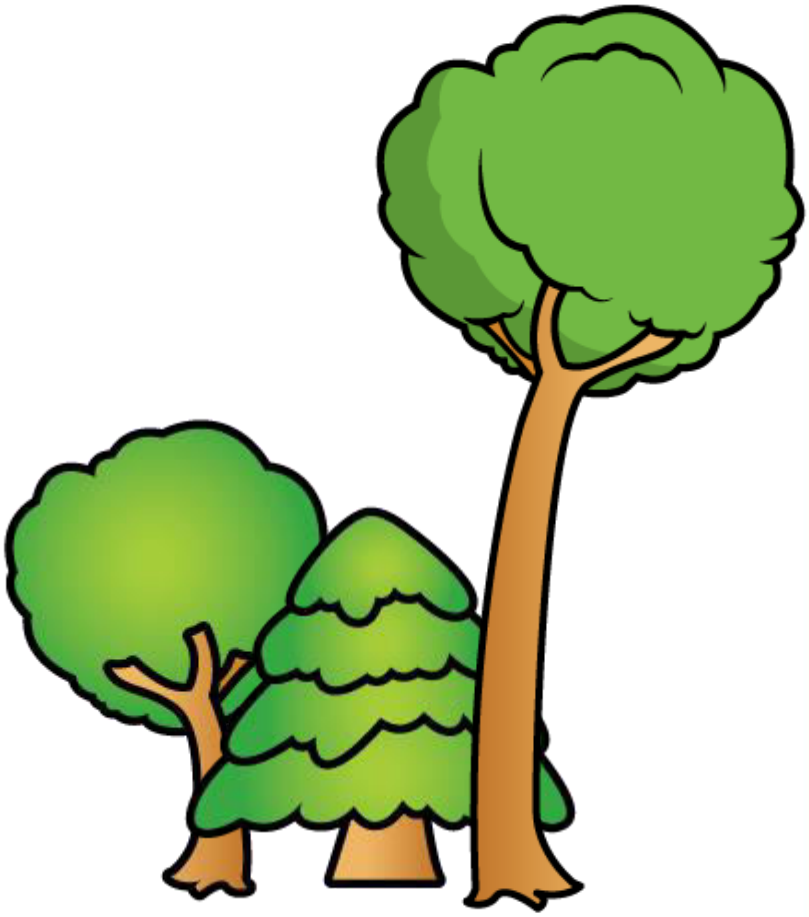

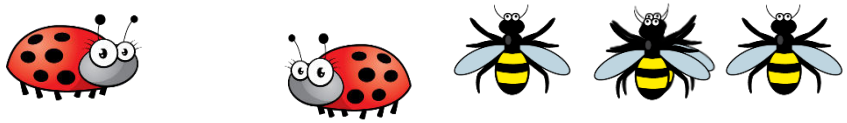

Who has more?

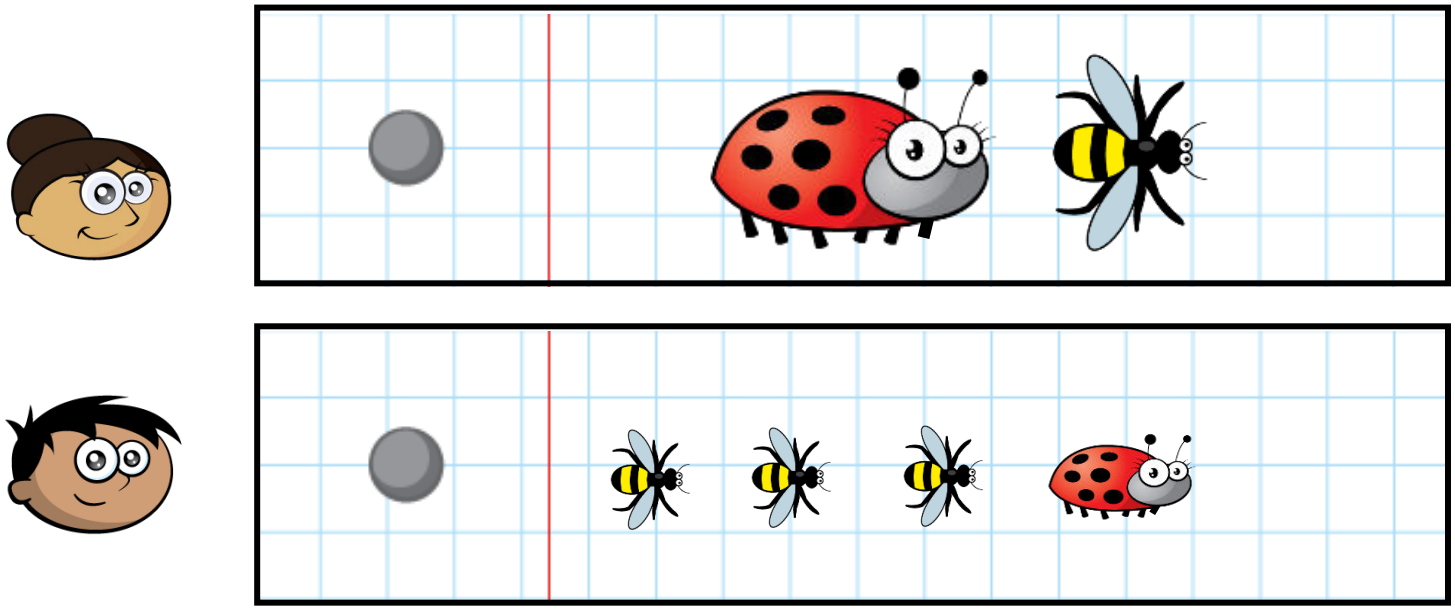

$$1 + 1 < 1 + 3$$

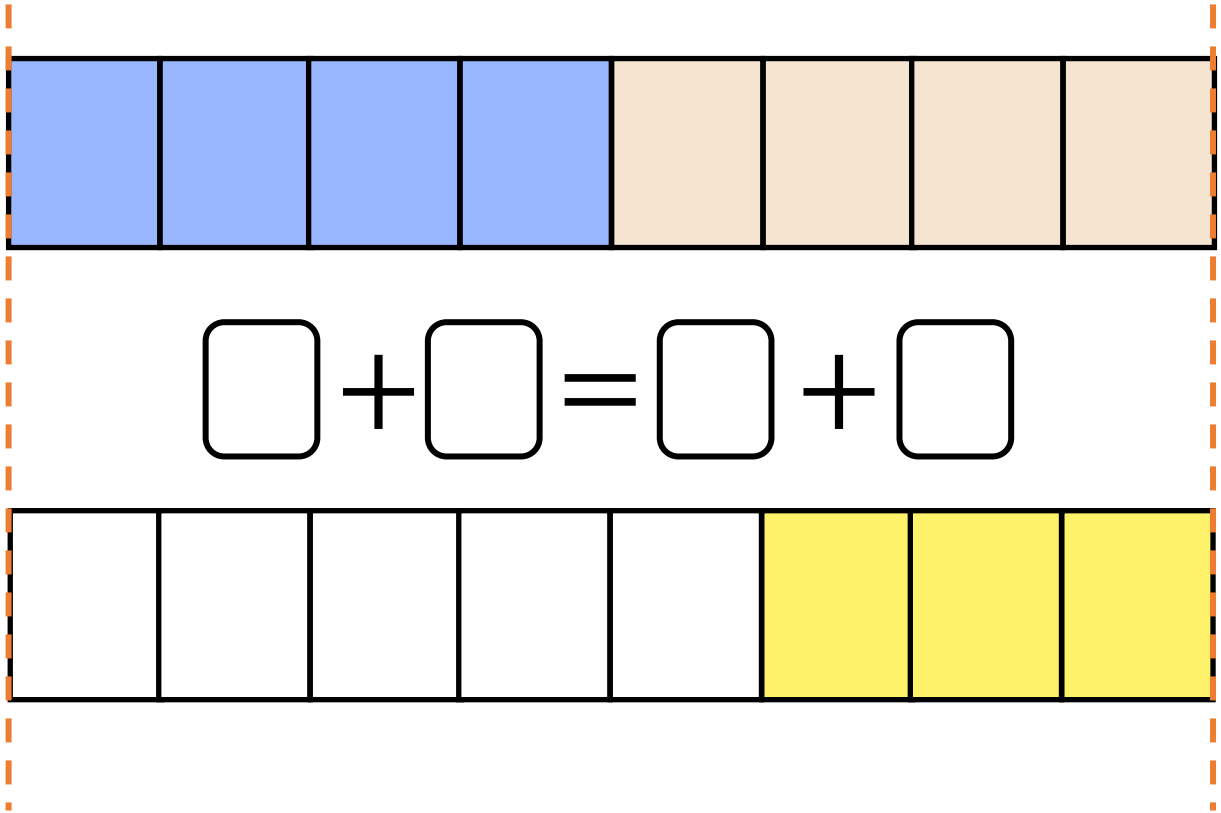

Have a think

YOUR TURN

Have a go at questions 1 and 2 on the worksheet

Have a think

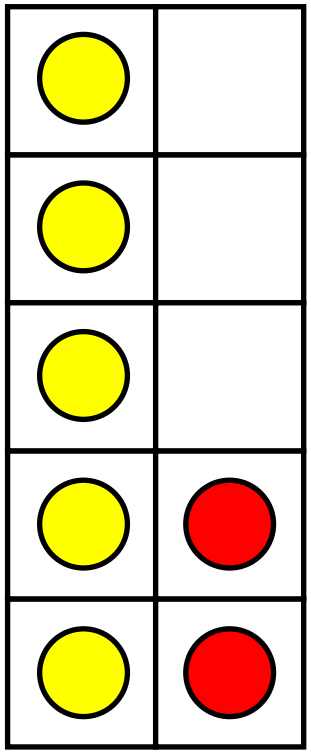

$5 + 2 > 5 + 1$

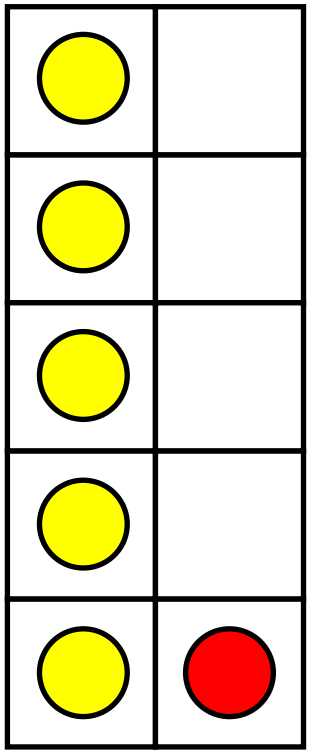

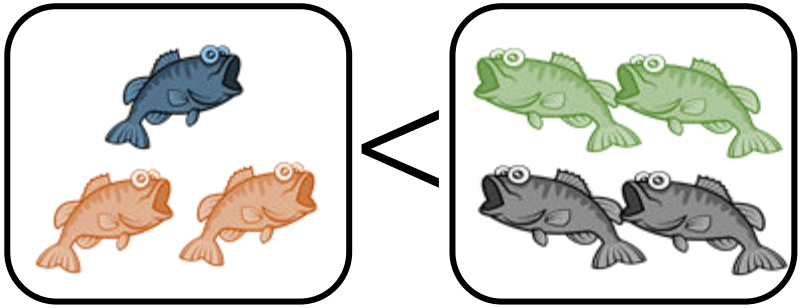

□ + □ < □ + □

Have a think

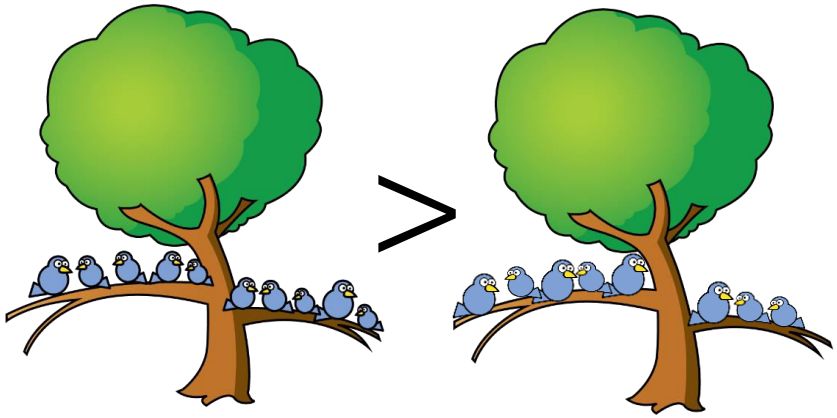

□ + □ ○ □ + □

YOUR TURN

Have a go at questions 3 and 4 on the worksheet

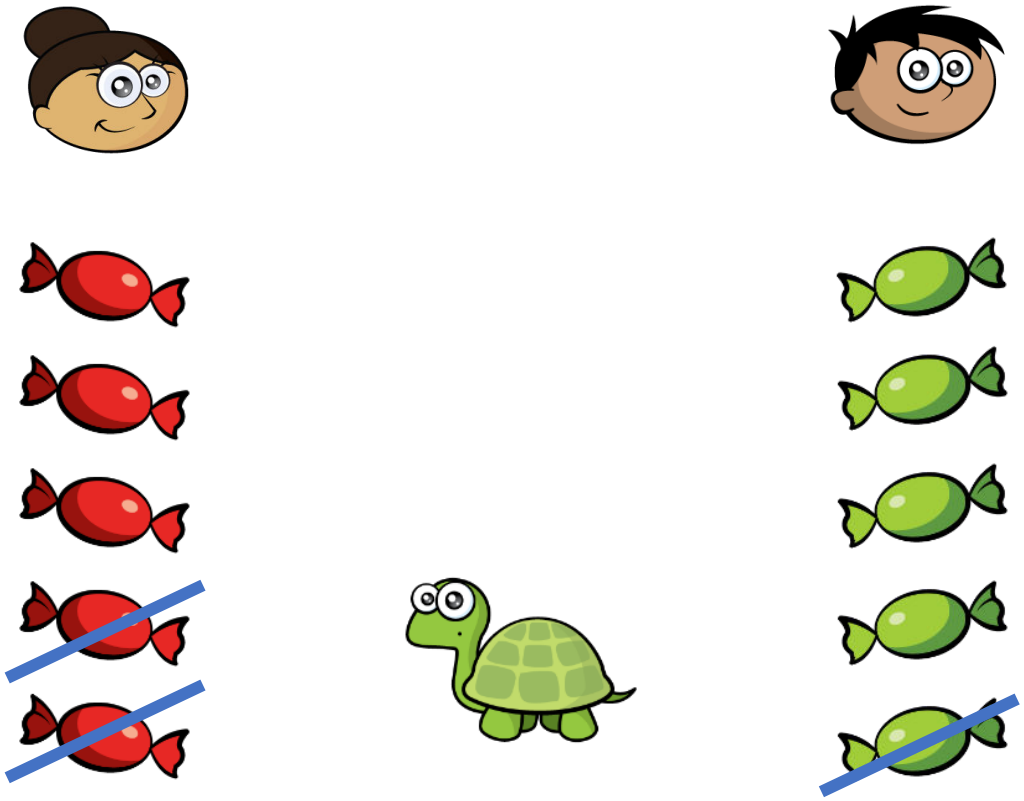

5 – 2 $\not\lessgtr$ 5 – 1

YOUR TURN

Have a go at questions 5 and 6 on the worksheet

White Rose Maths

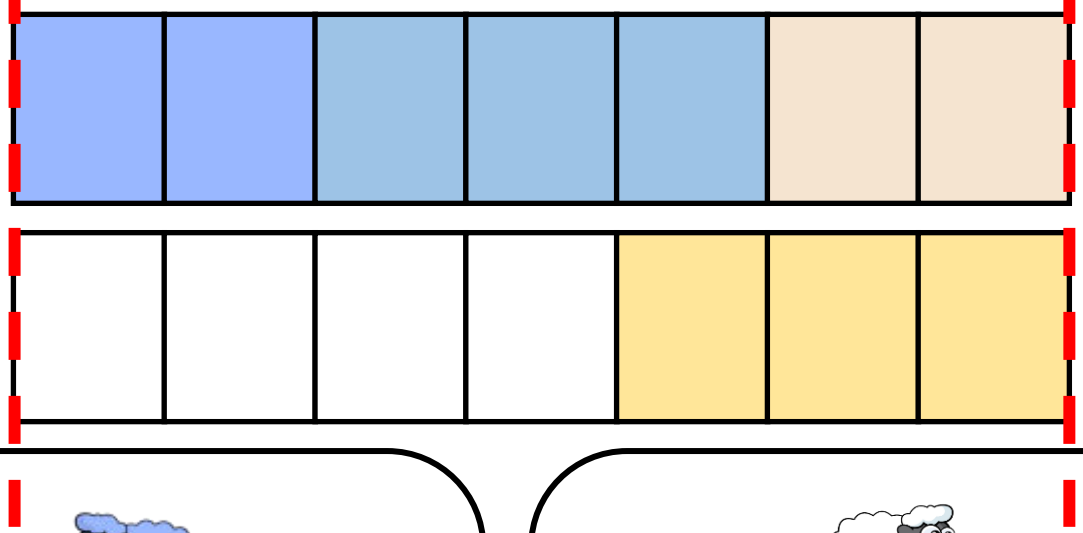

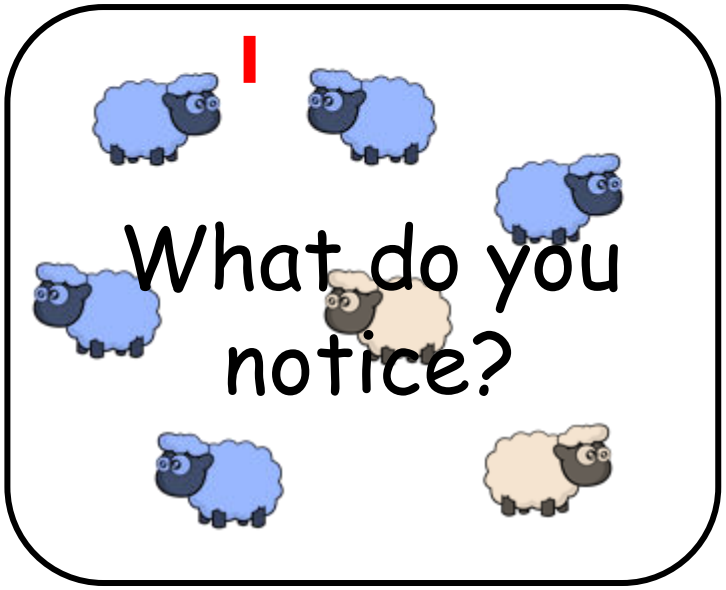

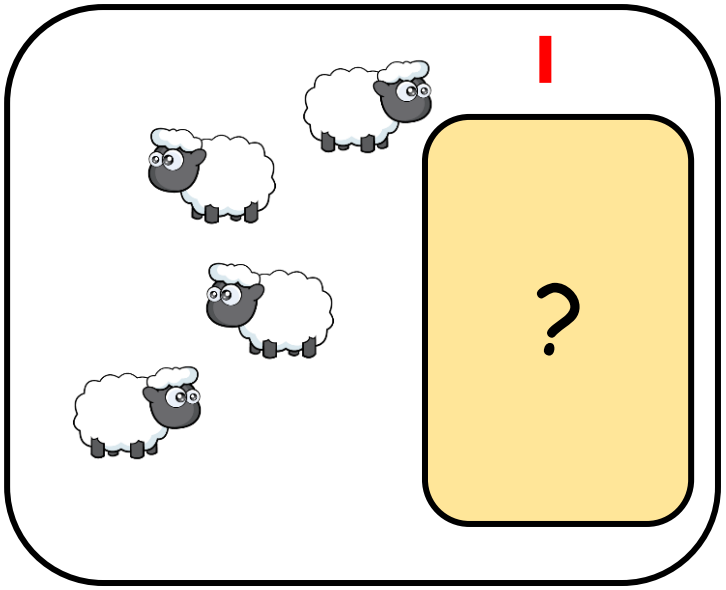

$5 + 2 = 4 + \square$

5 + 2 = 4 + 3

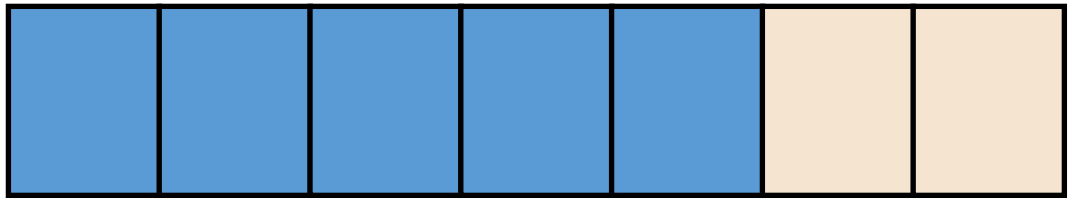

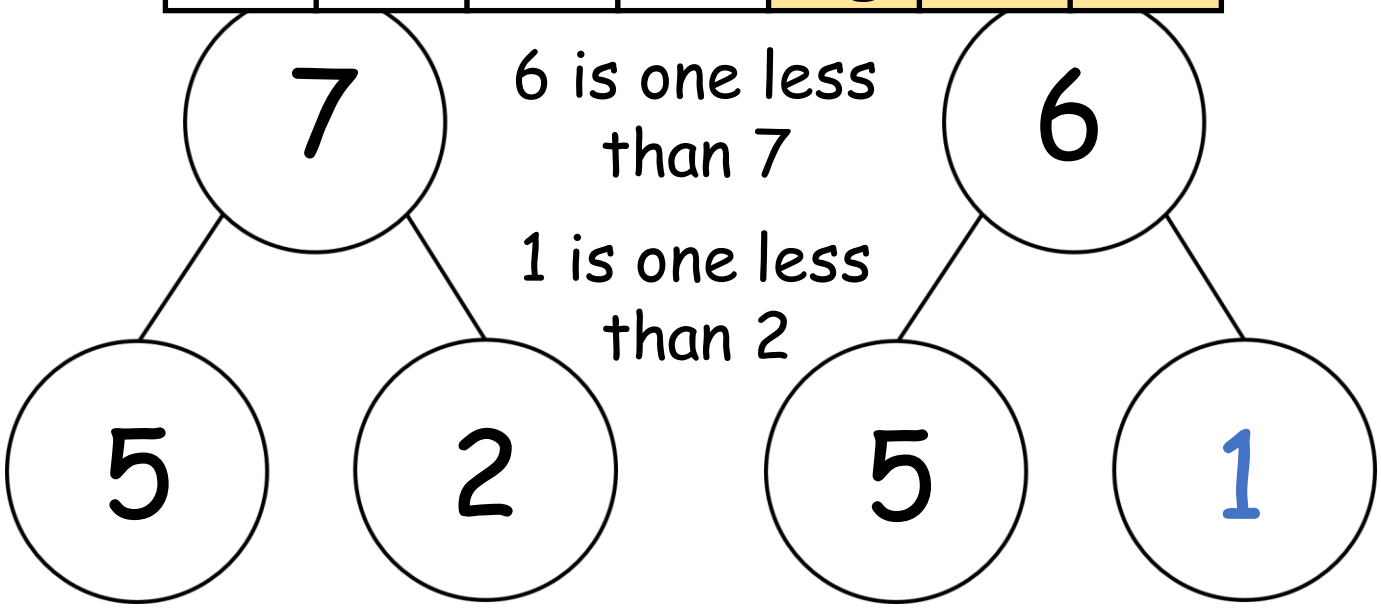

What's stayed the same?
What's changed?

6 is one less than 7

1 is one less than 2

YOUR TURN

Have a go at the rest of the worksheet

White Rose Maths