Fact families – addition and subtraction bonds to 20

1 What number bonds to 20 are represented?

The first one has been done for you.

a)

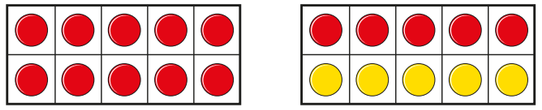

15 + 5 = 20

b)

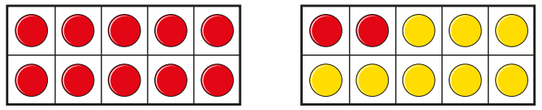

☐ + ☐ = ☐

c)

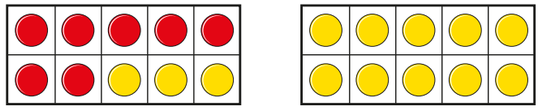

☐ + ☐ = ☐

d) How many other number bonds to 20 can you make using counters and ten frames?

_____

_____

2 Complete the fact family.

a)

15 + 2 = 17

17 = 15 + 2

2 + 15 = ☐

☐ = ☐ + ☐

17 – 15 = ☐

☐ = ☐ – ☐

☐ – ☐ = ☐

☐ = ☐ – ☐

b)

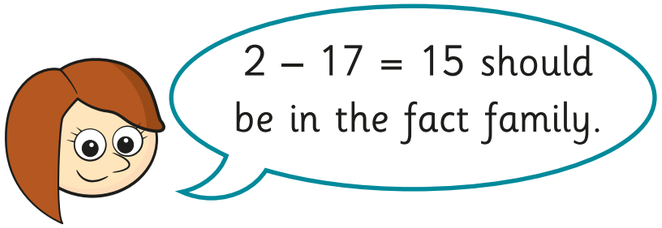

Explain why Rosie is wrong.

© White Rose Maths 2019

3

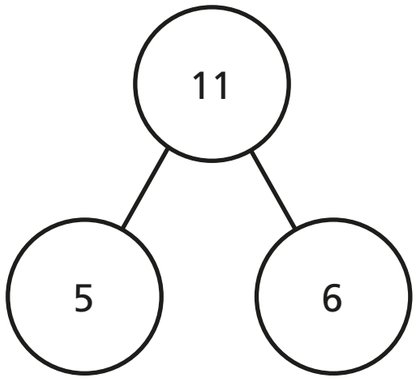

Complete the number sentences for the part-whole model.

	+		=	
	−		=	
	+		=	
	−		=	

Are there any other number sentences in this fact family?

Talk about it with a partner.

4

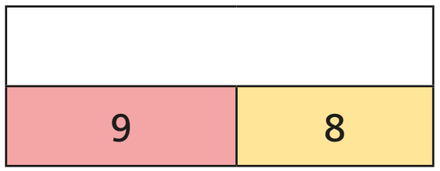

There are 9 boys and 8 girls in a class.

Complete the bar model to represent this.

Write the fact family for the bar model.

_____

_____

5 Circle any incorrect calculations.

3 + 7 = 10	10 = 3 + 7
7 + 3 = 10	10 = 7 + 3
10 − 7 = 3	7 − 3 = 10
3 − 10 = 7	7 = 10 − 3

Explain any mistakes that have been made.

6 Here are some number cards.

5	2	7	13	6

Choose three number cards to complete the number sentence.

	+		=	

Write the fact family for this calculation.

Compare answers with a partner.

© White Rose Maths 2019