https://vimeo.com/463009983
Video Link

SPOT THE PATTERN – MAKING IT EXPLICIT

GET READY

White Rose Maths

1) Complete the calculations.

$2 + 4 =$ $\quad$ $8 - 3 =$

$20 + 40 =$ $\quad$ $80 - 30 =$

$200 + 400 =$ $\quad$ $800 - 300 =$

2) What is 2 more than 5?

What is 2 more than 50?

3)

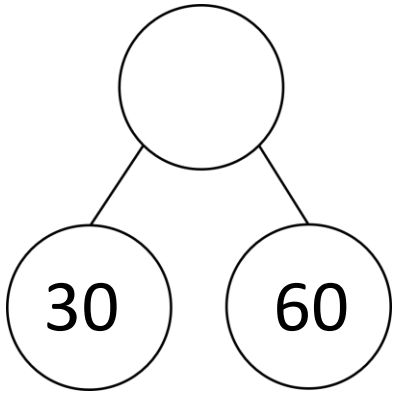

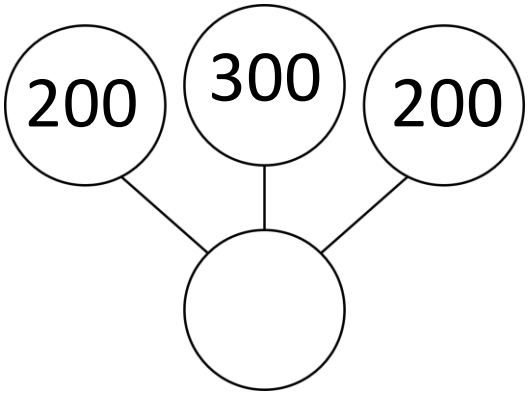

Complete the part-whole models

1) Complete the calculations.

$2 + 4 = 6$

$20 + 40 = 60$

$200 + 400 = 600$

$8 - 3 = 5$

$80 - 30 = 50$

$800 - 300 = 500$

2) What is 2 more than 5? 7

What is 20 more than 50? 70

3)

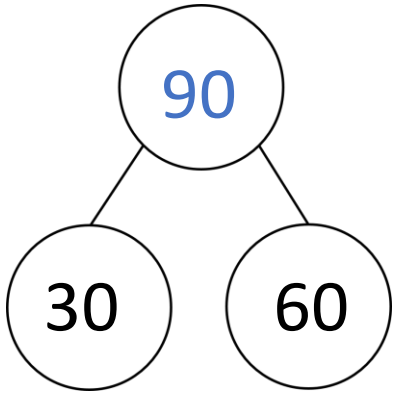

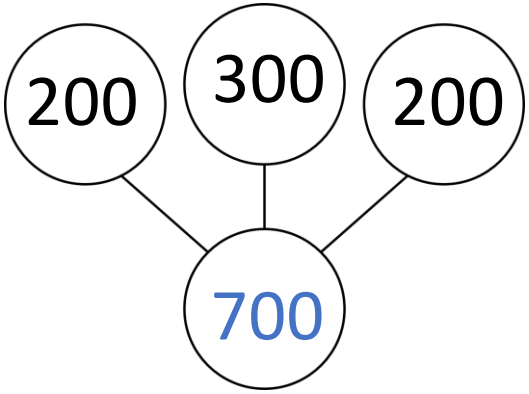

Complete the part-whole models

LET'S LEARN

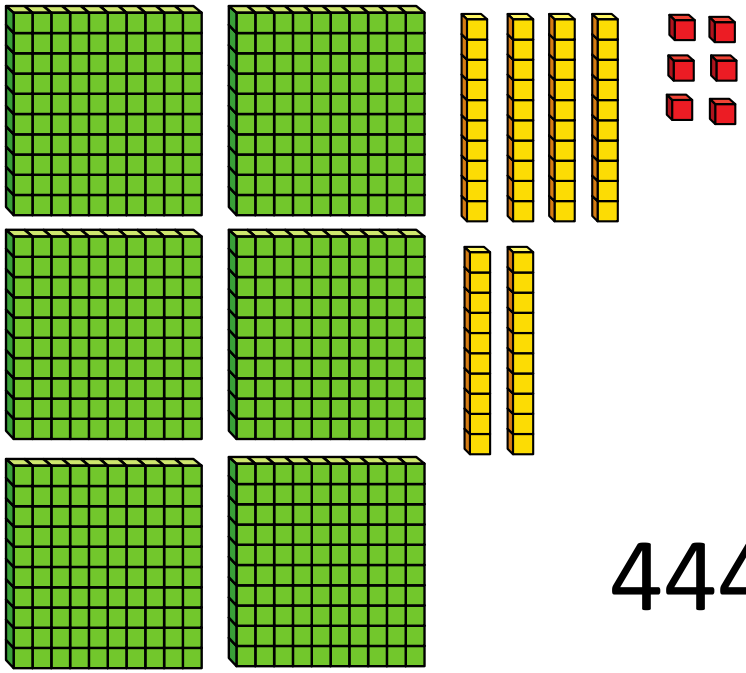

$$444 + 2 = 446$$

$$444 + 20 = 464$$

$$444 + 200 = 644$$

What could Annie's new number be?

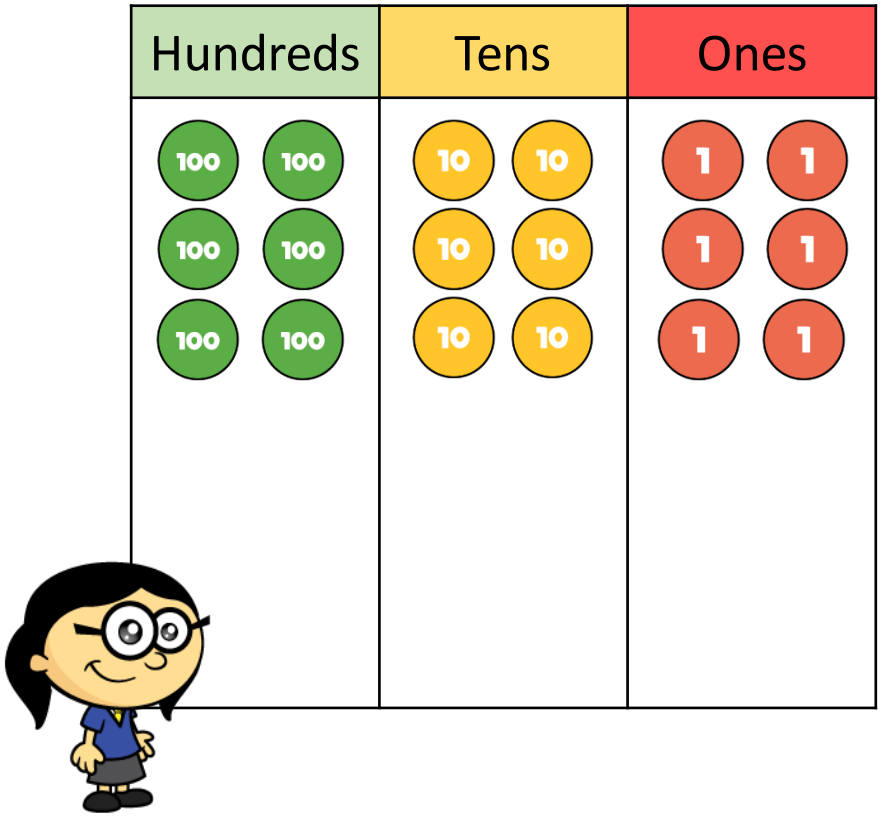

$666 - 200 = 466$

$666 - 20 = 646$

$666 - 2 = 664$

Have a think

YOUR TURN

Have a go at questions 1 - 3 on the worksheet

Hundreds	Tens	Ones
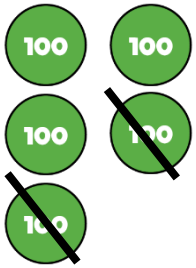	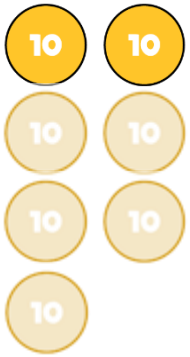	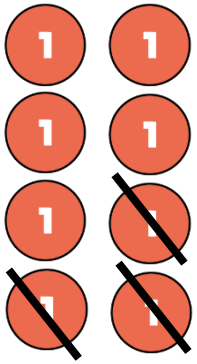
5	2	8

Have a think

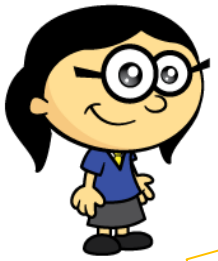

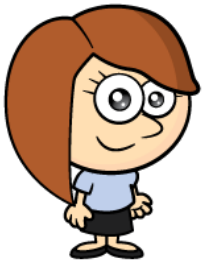

525

– 3

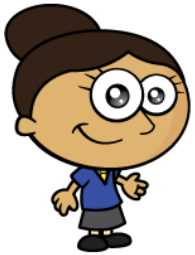

578

+ 50

328

– 200

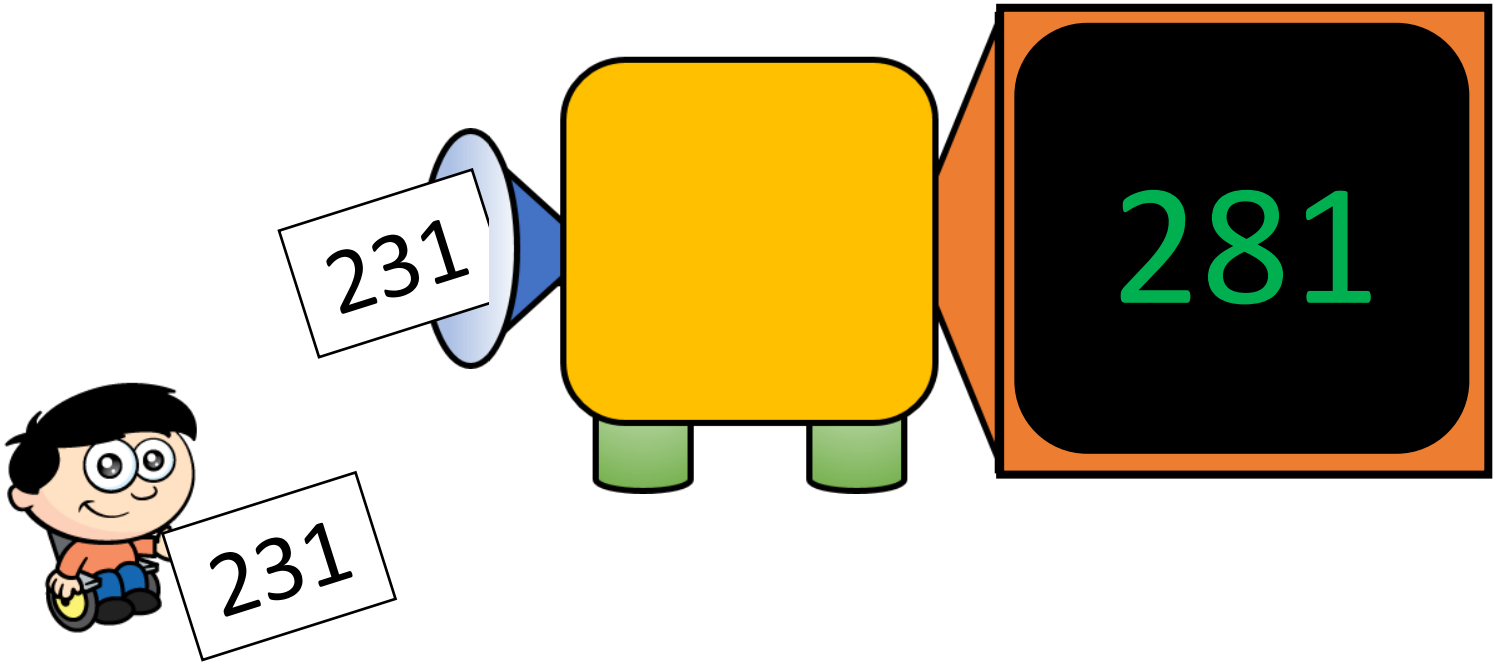

Dexter puts in 231 He gets out 281

Dexter puts in 231 He gets out 281

Whitney puts in 317 She gets out 367

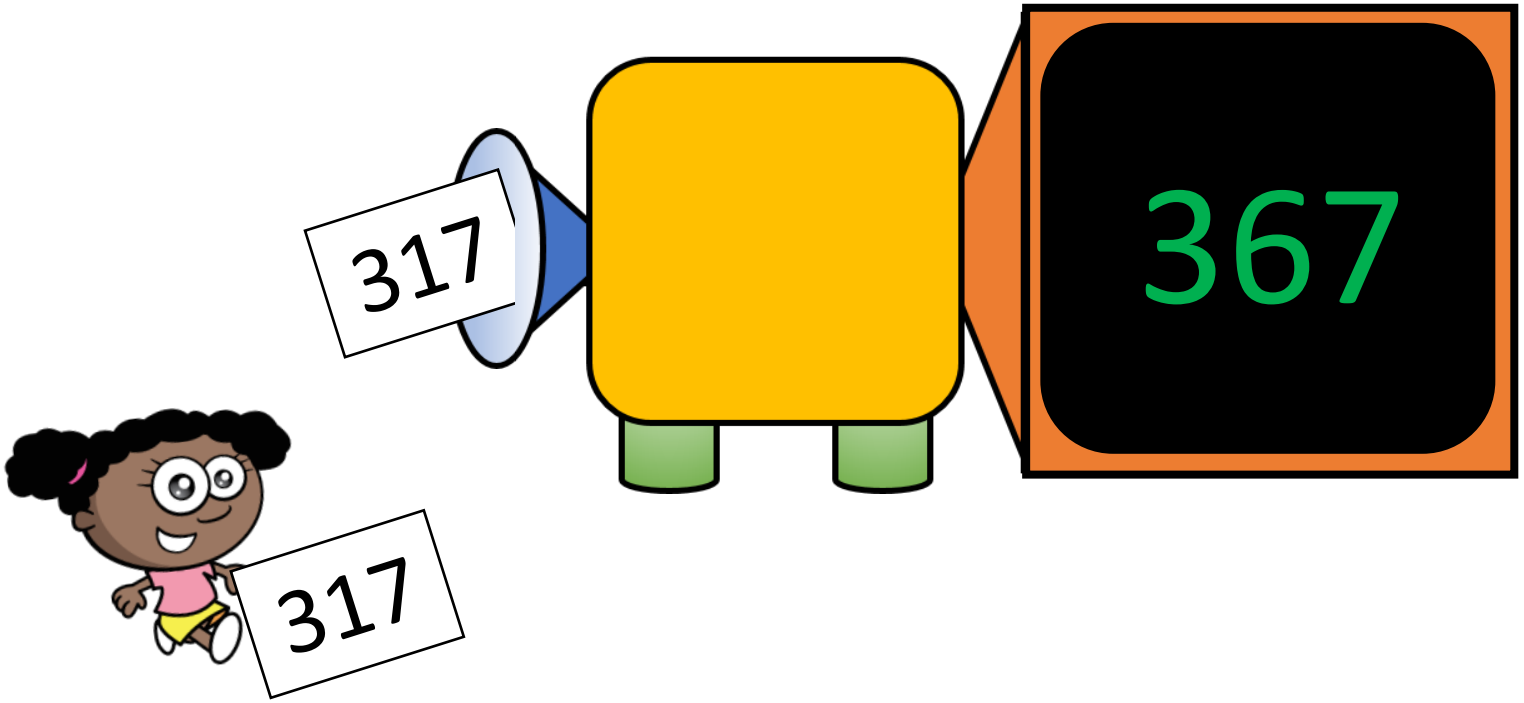

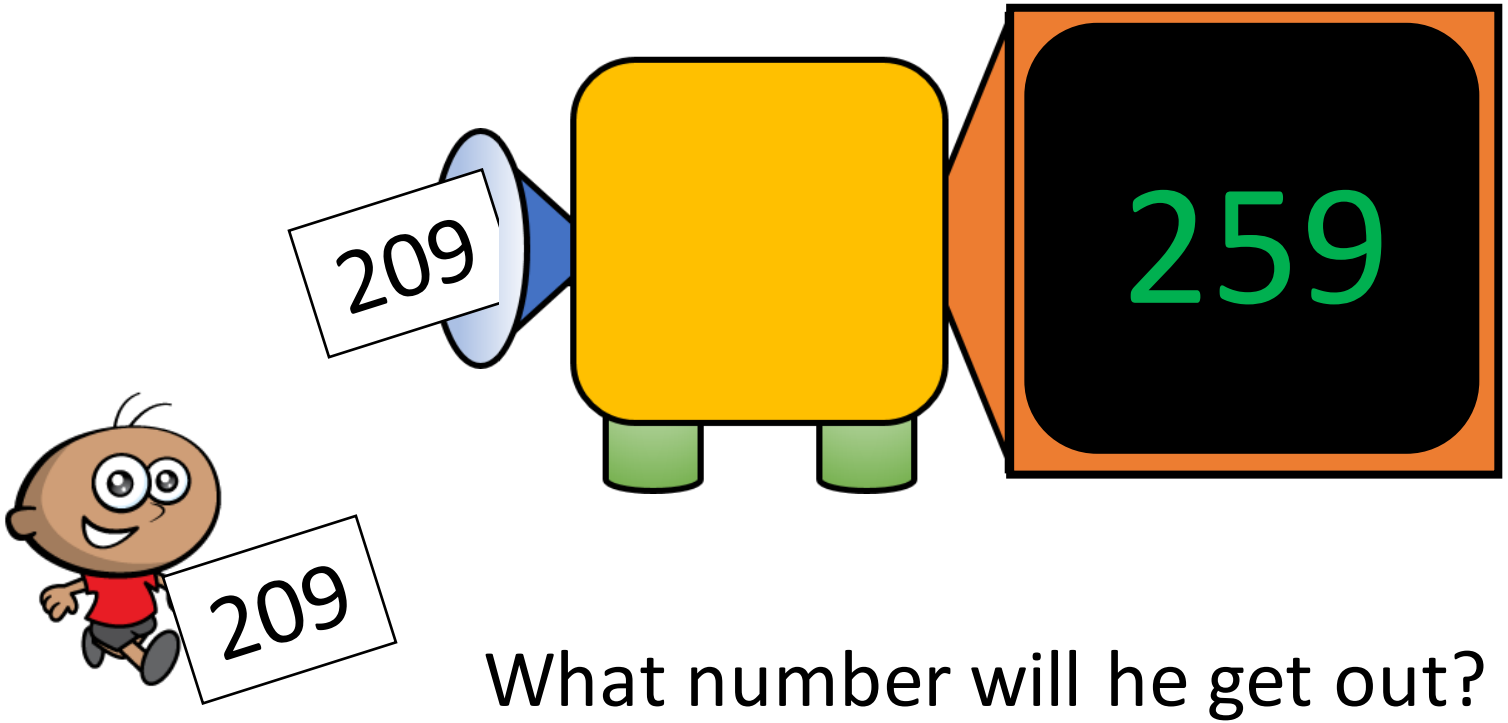

Dexter puts in 231

He gets out 281

Whitney puts in 317

She gets out 367

Tommy puts in 209

What number will he get out?

Dexter puts in 231 He gets out 281

Whitney puts in 317 She gets out 367

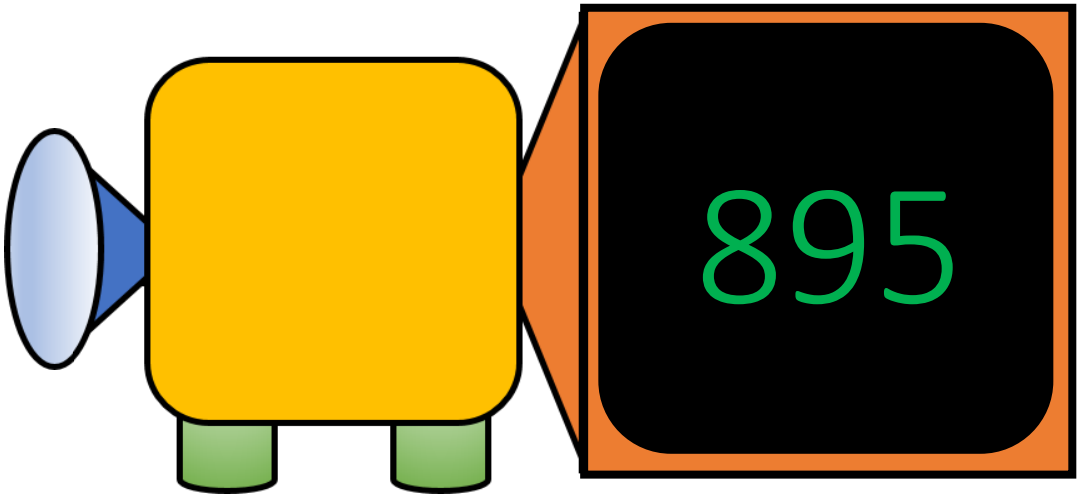

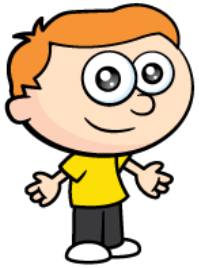

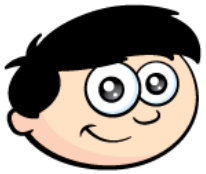

What number did Ron put in?

2 8 7

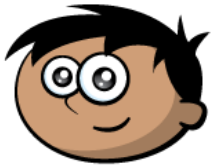

Add 400

Subtract 30

Subtract 5

Subtract 10

687 657 652 642

What will their new number be?

Have a think

YOUR TURN

Have a go at the rest of the questions on the worksheet