ADD AND SUBTRACT TENS

White Rose Maths

GET READY

White Rose Maths

1) When you add two odd numbers the total will be odd.

Always | Sometimes | Never

2) When you add two even numbers the total will be odd.

Always | Sometimes | Never

3) When you add an odd number and an even number the total will be odd.

Always | Sometimes | Never

When you add two odd numbers the total will be odd.

Always | Sometimes | Never

When you add two even numbers the total will be odd.

Always | Sometimes | Never

When you add an odd number and an even number the total will be odd.

Always | Sometimes | Never

LET'S LEARN

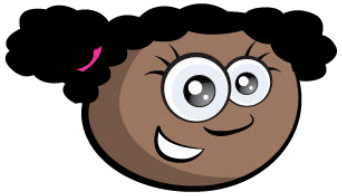

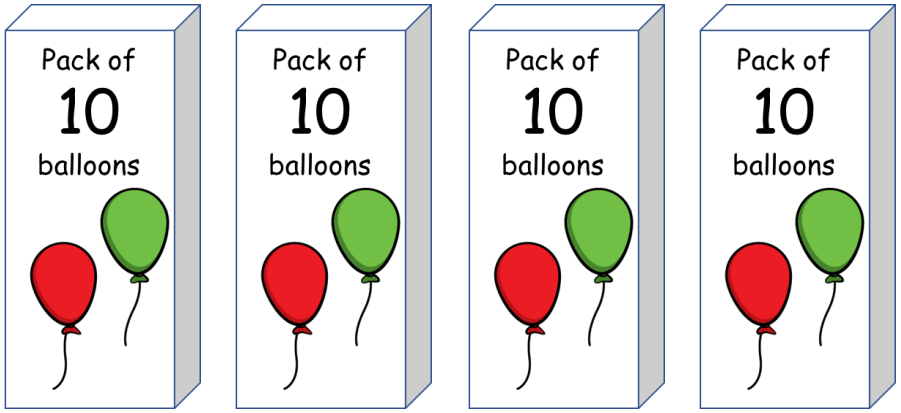
Pack of
10
balloons
Pack of
10
balloons
Pack of
10
balloons
Pack of
10
balloons

10 20 30 40

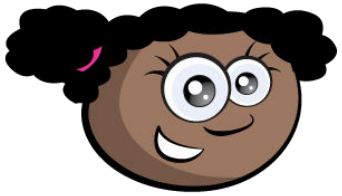

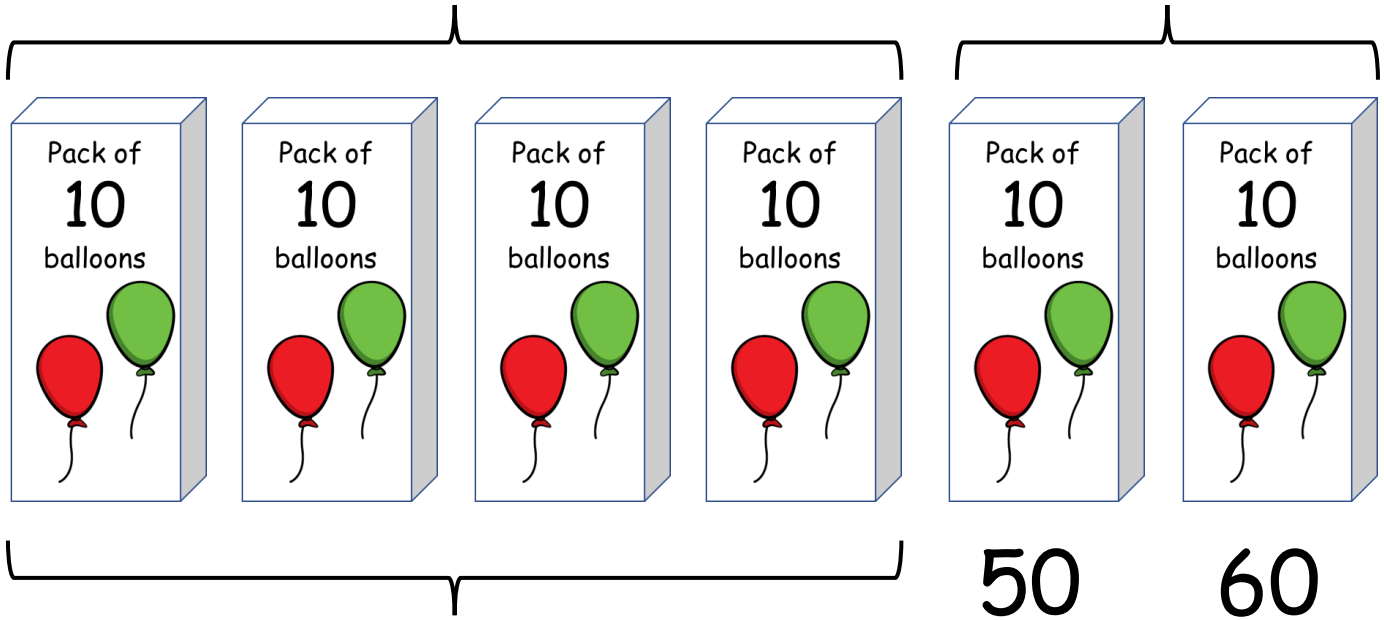

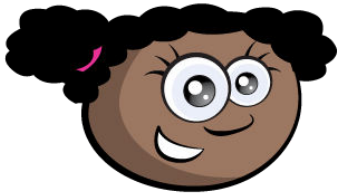

Have a think

4 + 2

Have a think

3 + 3

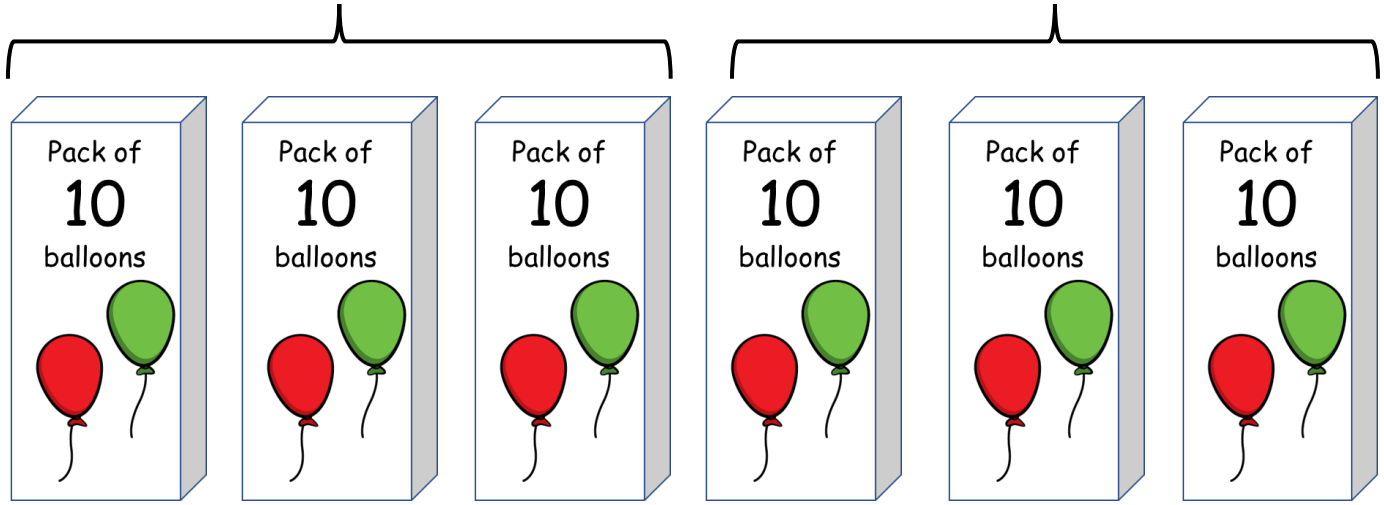

30 40 50 60

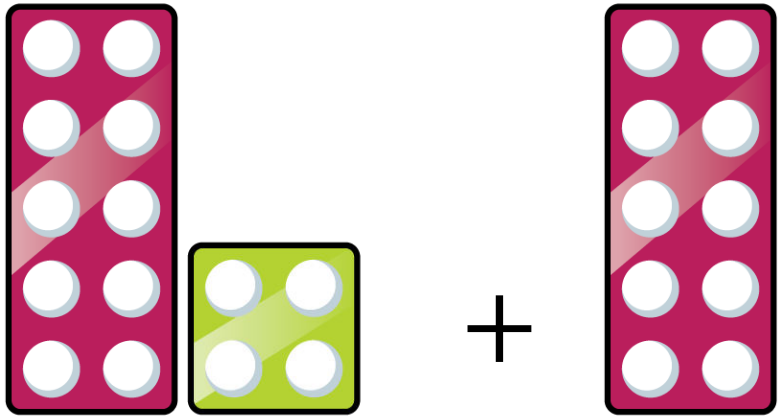

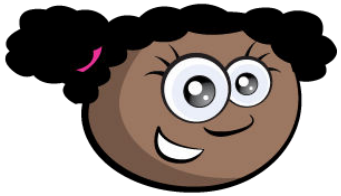

				TO
14	+	10	=	24

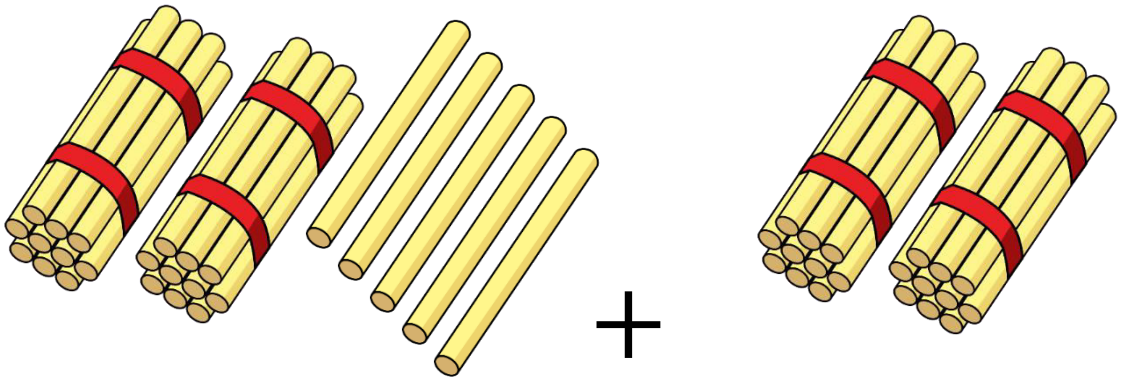

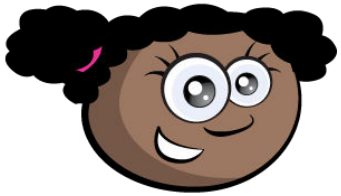

				TO
25	+	20	=	45

YOUR TURN

Have a go at questions 1 - 3 on the worksheet

White Rose Maths

1	2	3	4	5	6	7	8	9	10
11	12	13	14	15	16	17	18	19	20
21	22	23	24	25	26	27	28	29	30
31	32	33	34	35	36	37	38	39	40
41	42	43	44	45	46	47	48	49	50
51	52	53	54	55	56	57	58	59	60
61	62	63	64	65	66	67	68	69	70
71	72	73	74	75	76	77	78	79	80
81	82	83	84	85	86	87	88	89	90
91	92	93	94	95	96	97	98	99	100

Have a think

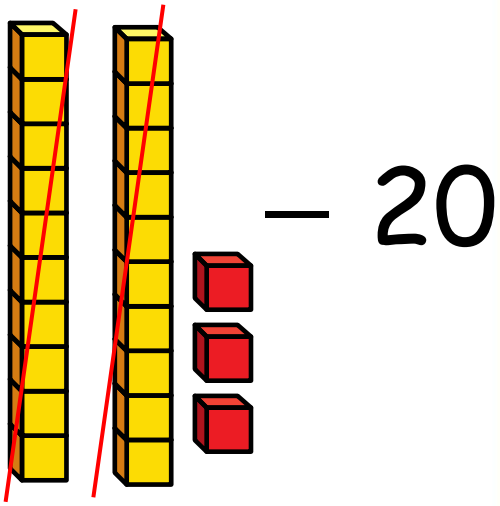

$23 - 20 = 3$

Have a think

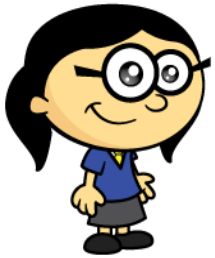

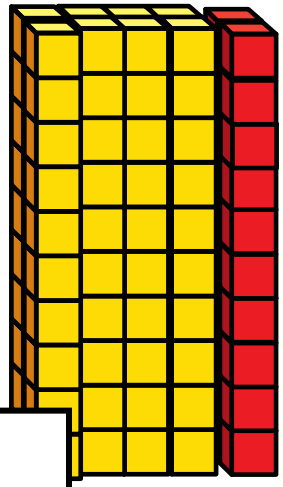

25 + 30

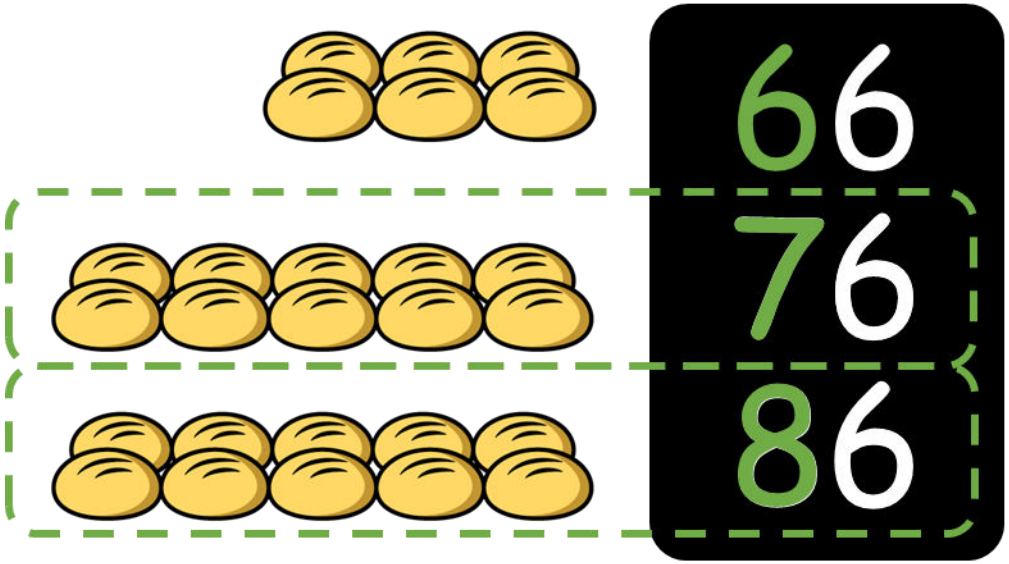

How many?

Have a think

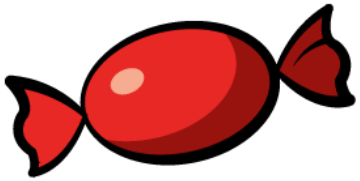 = 10 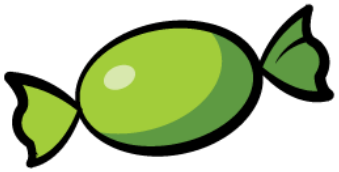 = 30 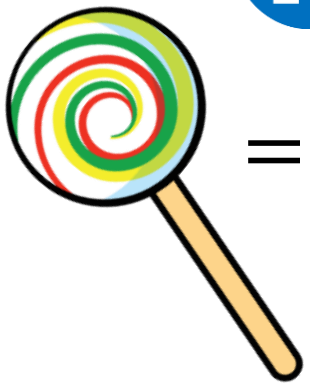 = 50

40 = 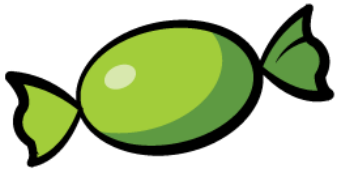 + 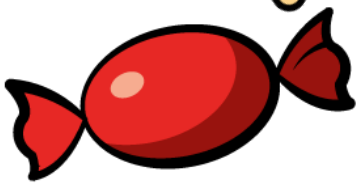

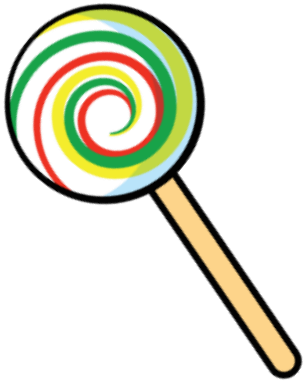 − 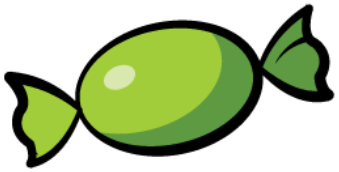 = 20

YOUR TURN

Have a go at the rest of the worksheet