https://vimeo.com/480212725

MAKE ARRAYS

GET READY

White Rose Maths

1) Count in 2s until you get to 20

2) Count in 5s until you get to 20

3) Can you count in 3s and get to 20?

1)

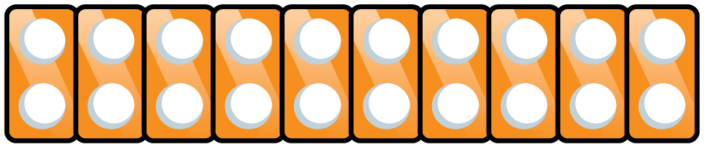

Count in 2s until you get to 20

2)

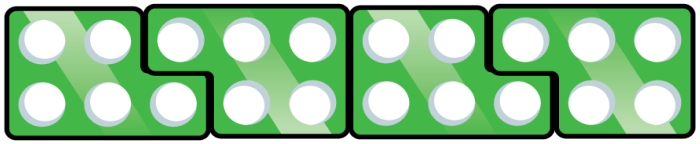

Count in 5s until you get to 20

3)

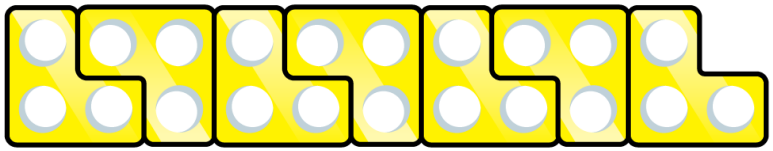

Can you count in 3s and get to 20?

LET'S LEARN

Arrays have rows and columns

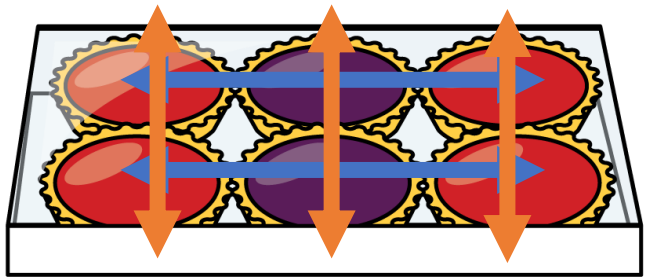

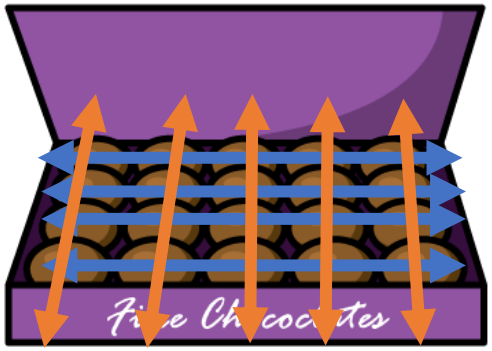

Rows

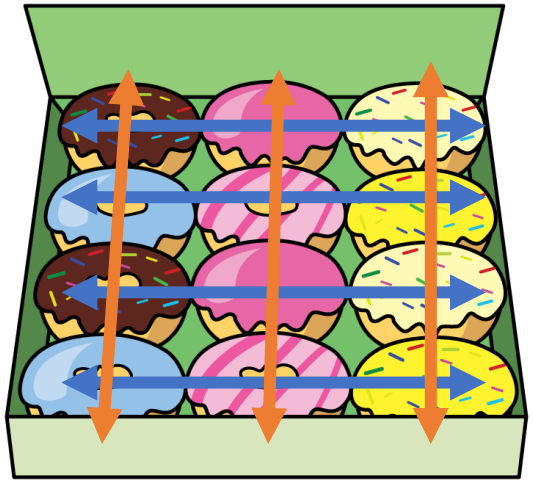

Columns

How many columns are in these arrays?

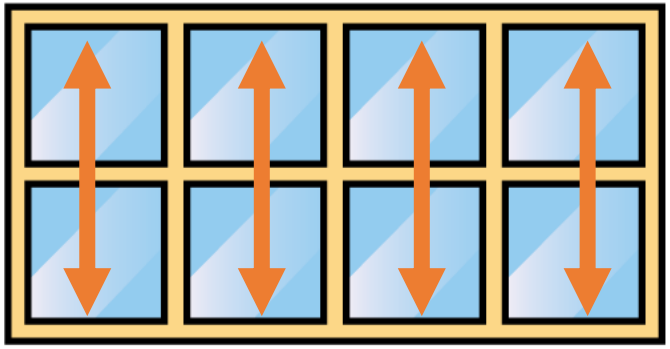

There are 4 columns.

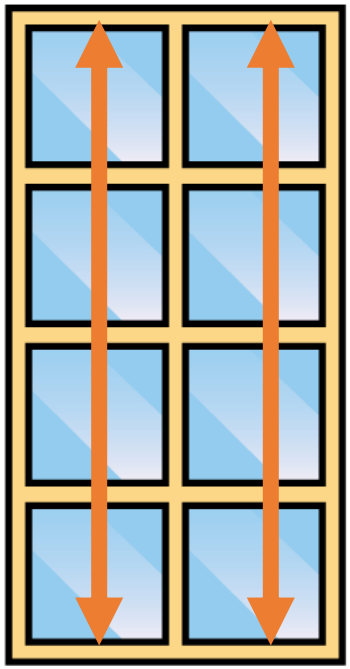

There are 2 columns.

How many rows are in these arrays?

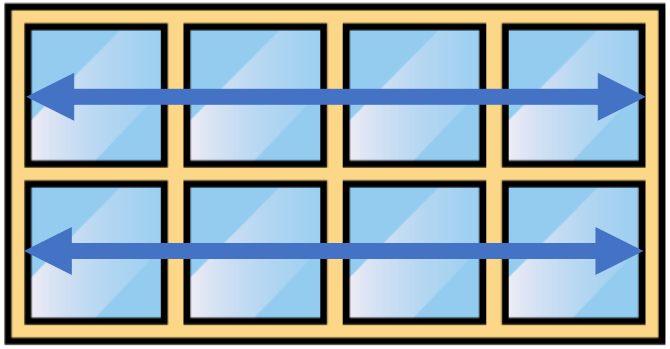

There are 2 rows.

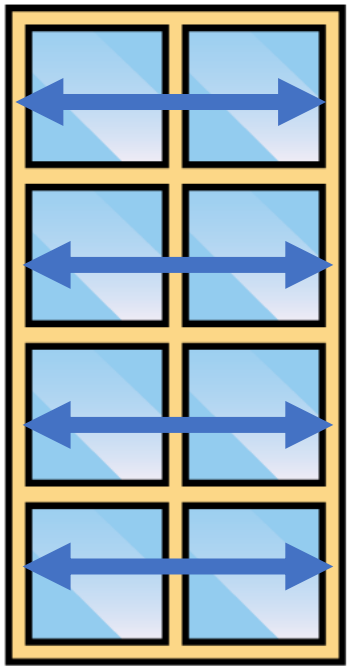

There are 4 rows.

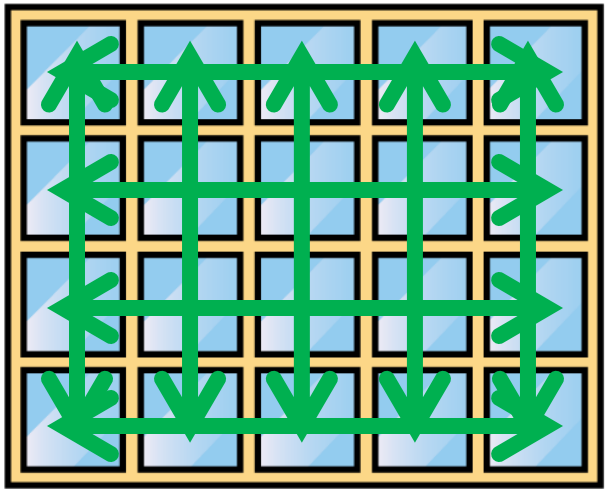

How many windows?

There are 4 rows.

There are 5 windows in each row.

There are 20 windows altogether.

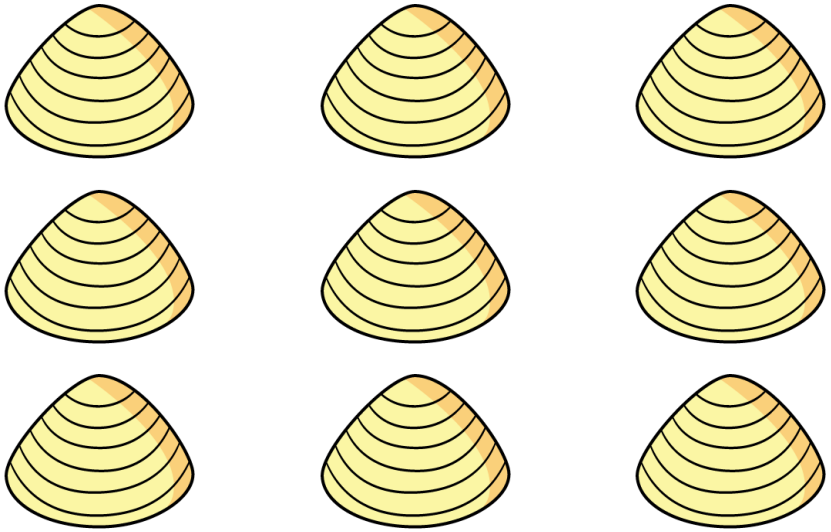

How many shells?

There are 3 rows.

There are 3 shells in each row.

There are 9 shells altogether.

YOUR TURN

Have a go at the questions on the worksheet