Make some numbers using tens and ones.

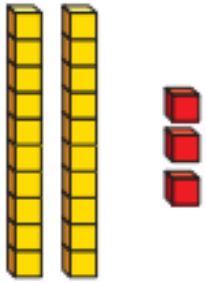

The base 10 show the number 23

Complete the sentence.

23 has ☐ tens and ☐ ones.

How do you know?

Complete the sentences.

a) 49 has ☐ tens and ☐ ones.

b) 92 has ☐ tens and ☐ ones.

c) 60 has ☐ tens and ☐ ones.

Which is the greater number in each pair?

Tick your answers.

a)

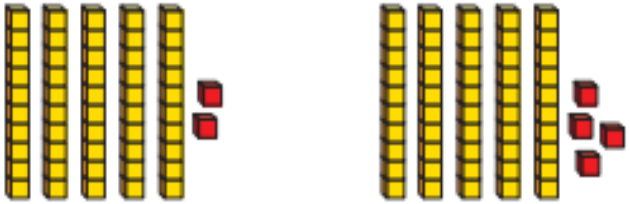

b)

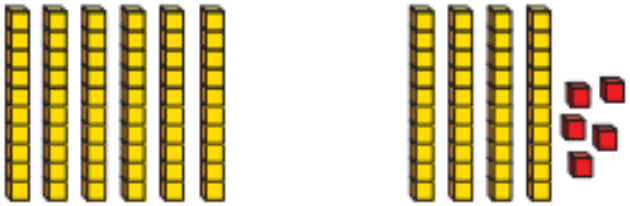

c)

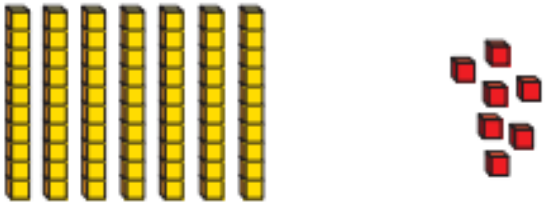

How do you know?

Choose a number card and make that number using tens and ones equipment

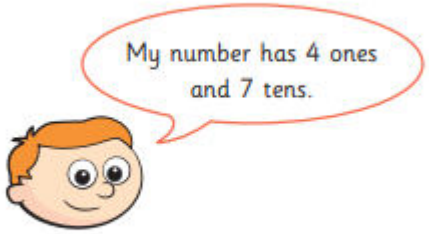

Ron is thinking of a number.

What number is Ron thinking of?

Write your own thinking of a number problem

Can your friend answer your problem?

Use base 10

a) Make a number greater than 50

What number did you make?

b) Make a number less than 90

What number did you make?

c) Make a number greater than 80 but less than 100

What number did you make?

Talk about your answers.

Write **greater than** or **less than** to complete the sentences.

a) 72 is _____ 83

b) 100 is _____ 99

c) 65 is _____ 56

Work in pairs to try out this problem.

Choose a number card and use that and another number to Make the largest possible number using the tens and ones Equipment. What numbers do you make? Could you have made a bigger number?

Fill in the missing numbers.

a) ☐ is greater than 57

b) ☐ is less than 41

c) ☐ is greater than 28 but less than 36

d) 65 is greater than ☐

How many tens and ones does each of your numbers have?

Use base 10

a) Make a number greater than 50

What number did you make? ☐

b) Make a number less than 90

What number did you make? ☐

c) Make a number greater than 80 but less than 100

What number did you make? ☐

Talk about your answers.

Write **greater than** or **less than** to complete the sentences.

a) 72 is _____ 83

b) 100 is _____ 99

c) 65 is _____ 56