Compare mass

1 Use the words **heavier** or **lighter** to complete the sentences.

a)

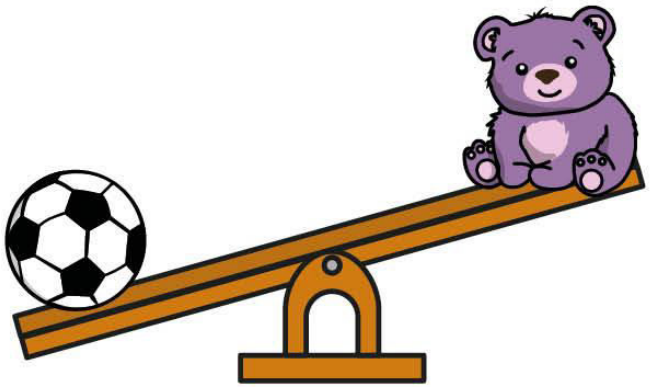

The ball is _____ than the teddy.

© White Rose Maths 2020

1 **b)**

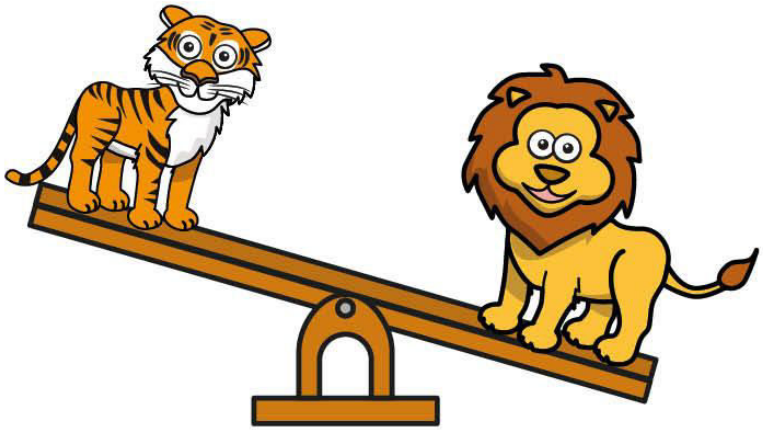

The tiger is _____ than the lion.

c)

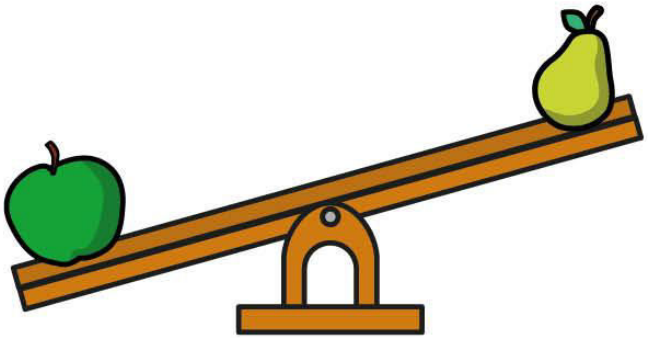

The pear is _____ than the apple.

The apple is _____ than the pear.

© White Rose Maths 2020

2 Tick the heavier object on each scale.

a)

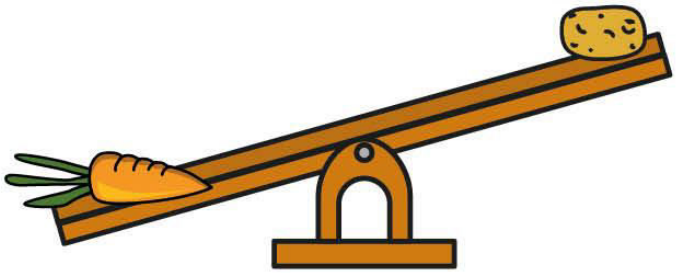

b)

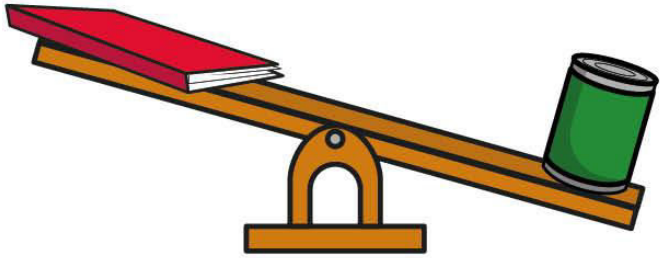

© White Rose Maths 2020

3 What is the mass of each object?

a)

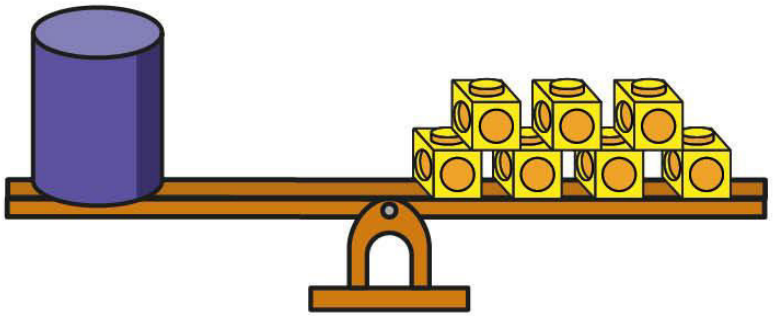

cubes

b)

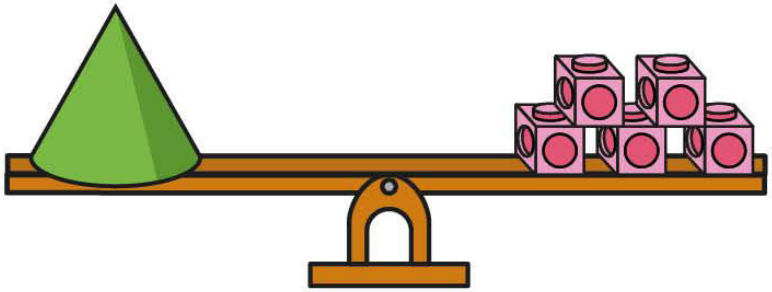

cubes

c) Which object is heavier? _____

© White Rose Maths 2020

4 Which object is heavier?

Tick your answer.

a)

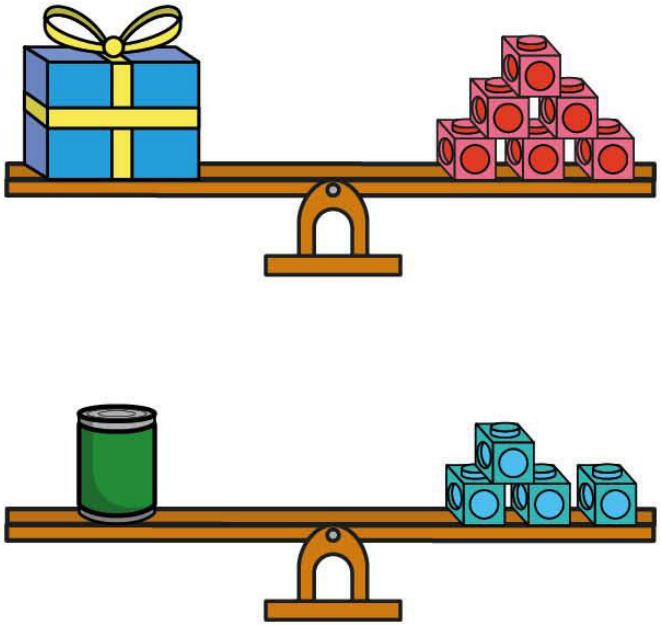

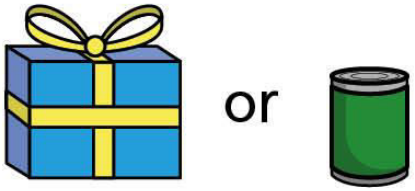

© White Rose Maths 2020

4 b)

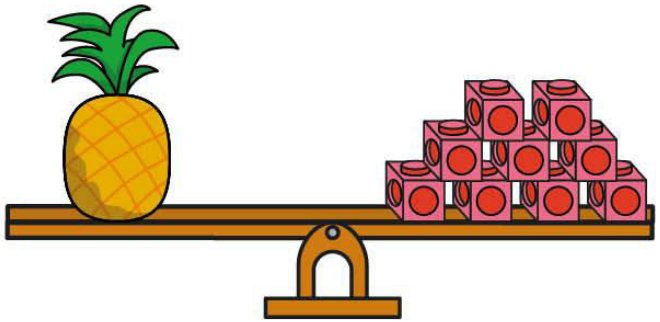

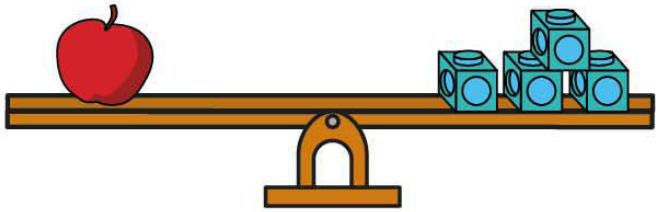

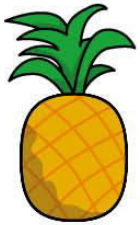

or

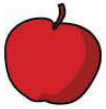

© White Rose Maths 2020

5

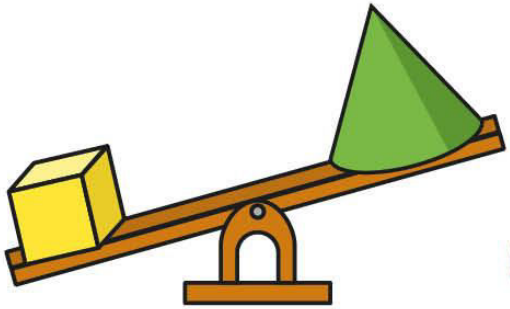

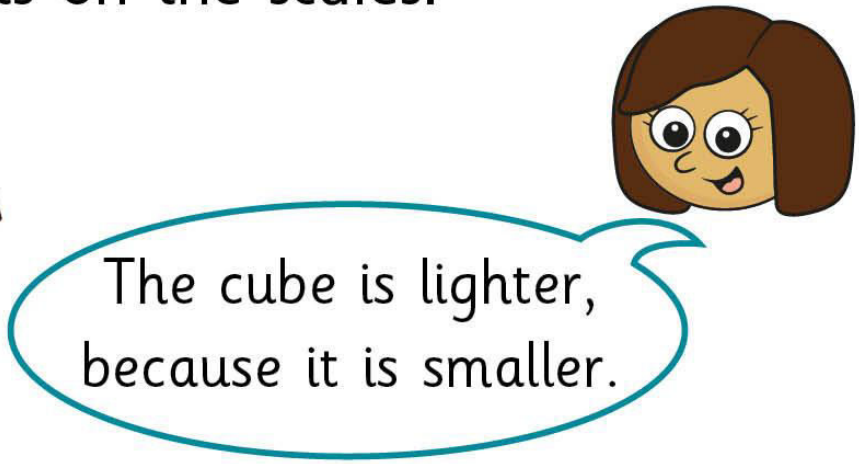

Kim puts two objects on the scales.

What mistake has Kim made?

© White Rose Maths 2020

6

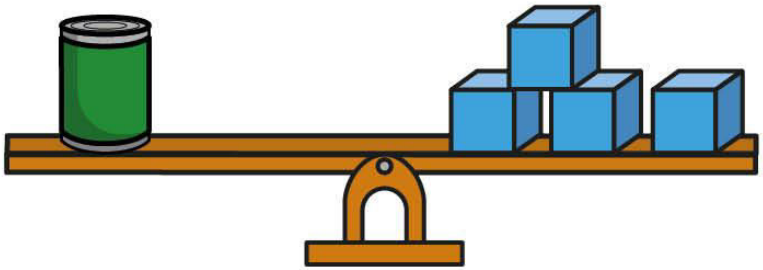

Dora balances a tin with blocks.

a) Complete the sentence.

1 tin has the same mass as ☐ blocks.

b)

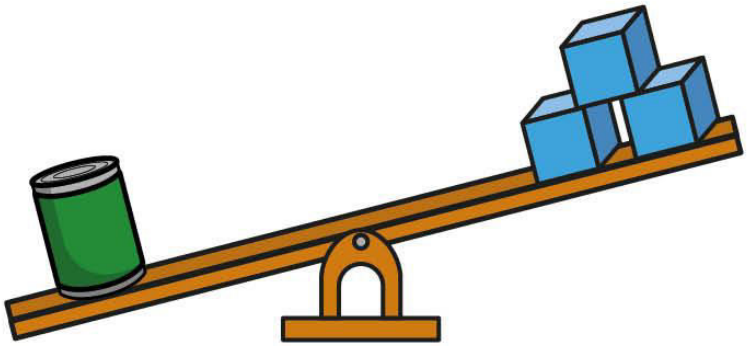

Explain why these scales do not balance.

© White Rose Maths 2020

7

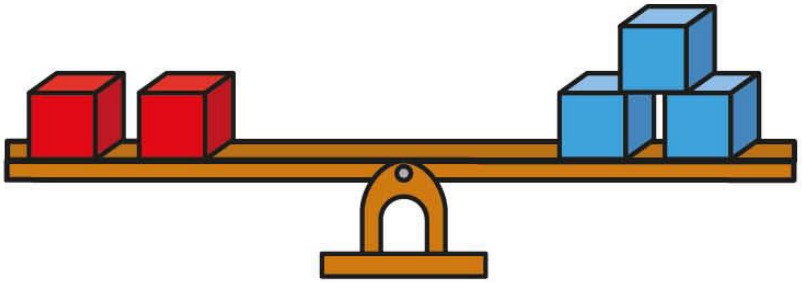

Which blocks are lighter?

Tick your answer.

Talk about your answer with a partner.

© White Rose Maths 2020