Measure mass

1 How much does each object weigh?

a)

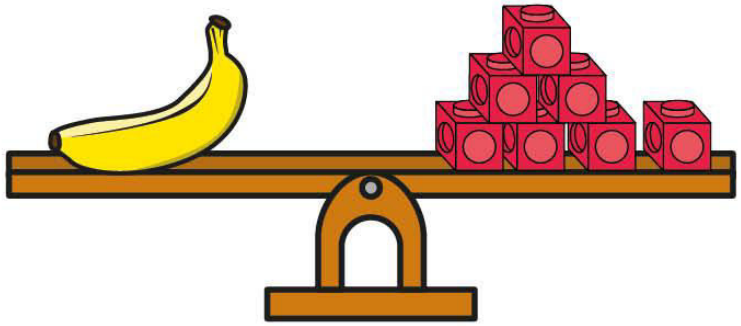

The banana weighs ☐ cubes.

© White Rose Maths 2019

1

b)

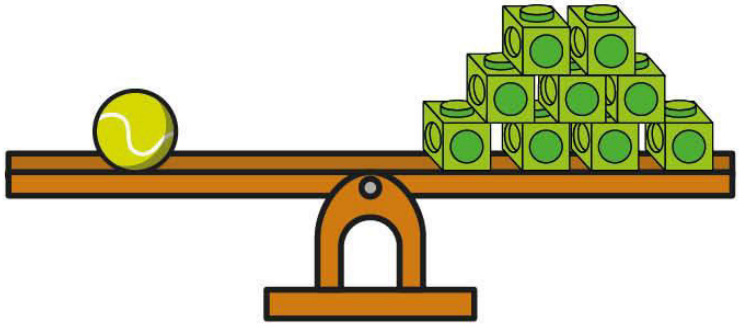

The tennis ball weighs ☐ cubes.

c)

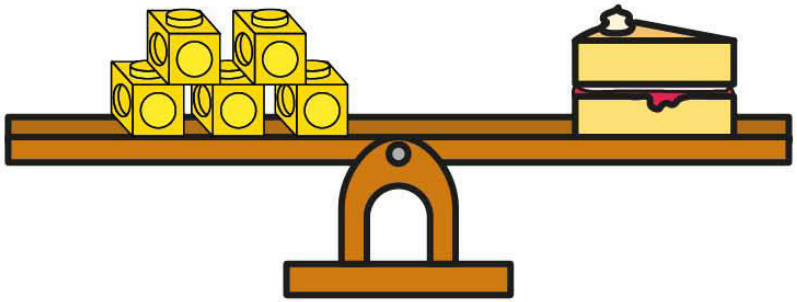

The slice of cake weighs ☐ cubes.

© White Rose Maths 2019

2 Draw cubes to balance the scales.

a)

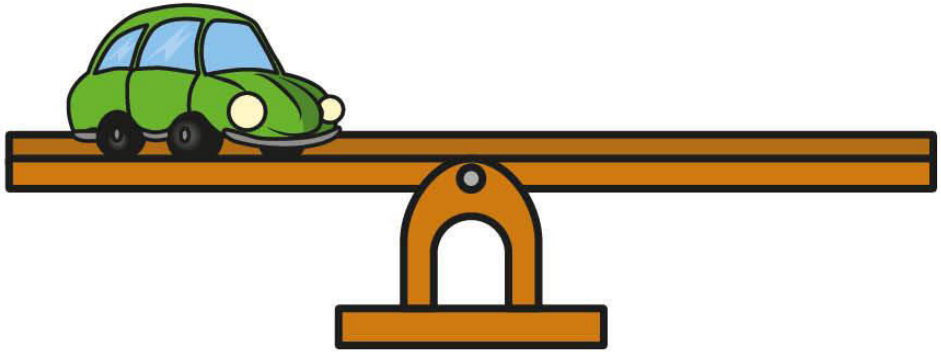

The toy car weighs 6 cubes.

© White Rose Maths 2019

2

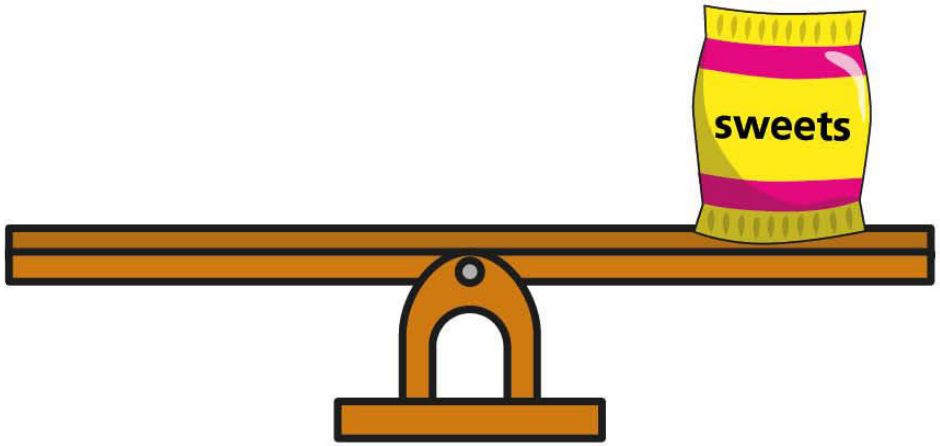

b) The sweets weigh 4 cubes.

© White Rose Maths 2019

3 Use cubes to weigh objects in your classroom.

Complete this sentence for each object.

_____ weighs ☐ cubes.

Compare answers with a partner.

© White Rose Maths 2019