Introduce weight and mass

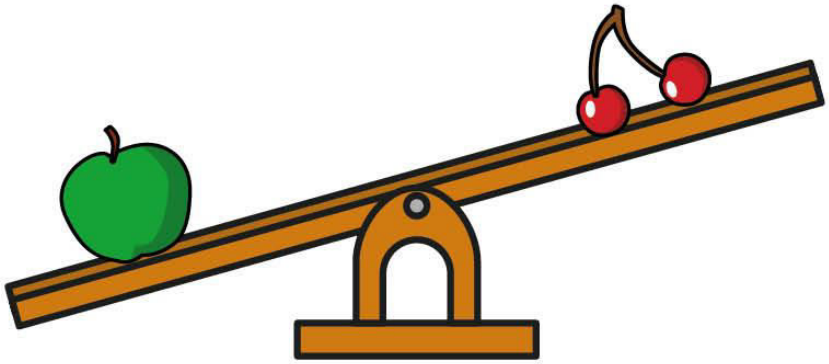

1 Which object is heavier?

Tick your answer.

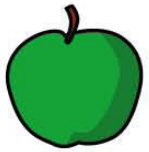 ☐

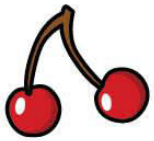 ☐

How do you know?

© White Rose Maths 2019

2 Which object is lighter?

Tick your answer.

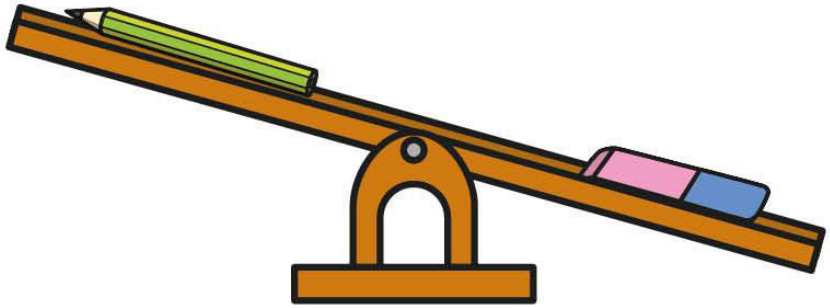

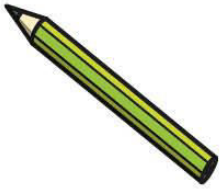

☐

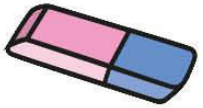

☐

How do you know?

© White Rose Maths 2019

3 The ball is lighter than the bottle.

Tick the picture that shows this.

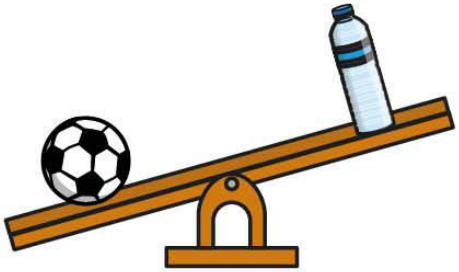

☐

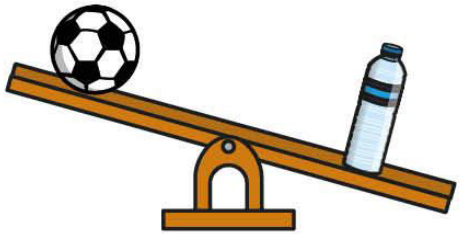

☐

© White Rose Maths 2019

4 Choose a phrase to complete the sentences.

more than | less than | the same as

a)

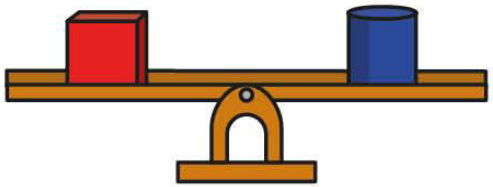

The cube weighs_____the cylinder.

b)

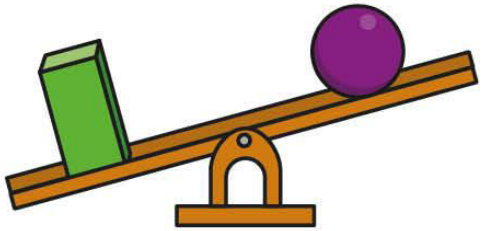

The cuboid weighs_____the sphere.

© White Rose Maths 2019