Solids, Liquids and Gases Quiz

www.twinkl.co.uk
Copyright © 2010 twinkl Ltd

Which of these is not a gas?

A Steam from a kettle

B Air

C The sea

www.twinkl.co.uk
Copyright © 2010 twinkl Ltd

Never mind. Keep trying!

www.twinkl.co.uk
Copyright © 2010 twinkl Ltd

Yay! Correct!

www.twinkl.co.uk
Copyright © 2010 twinkl Ltd

Is a balloon full of air or an empty balloon heavier?

A

A balloon full of air

B

An empty balloon

C

They are both the same

twinkl www.twinkl.co.uk
Copyright © 2010 twinkl Ltd

Never mind. Keep trying!

www.twinkl.co.uk
Copyright © 2010 twinkl Ltd

Yay! Correct!

www.twinkl.co.uk
Copyright © 2010 twinkl Ltd

What are the bubbles when you squeeze a cloth underwater?

A Water

B Air coming from spaces in the cloth

C Fibres from the cloth

www.twinkl.co.uk
Copyright © 2010 twinkl Ltd

Never mind. Keep trying!

www.twinkl.co.uk
Copyright © 2010 twinkl Ltd

Yay! Correct!

www.twinkl.co.uk
Copyright © 2010 twinkl Ltd

Which material is a liquid?

A Salt

B Body wash

C Helium

www.twinkl.co.uk
Copyright © 2010 twinkl Ltd

Never mind. Keep trying!

www.twinkl.co.uk
Copyright © 2010 twinkl Ltd

Yay! Correct!

www.twinkl.co.uk
Copyright © 2010 twinkl Ltd

Which material is a solid?

A Sponge

B Syrup

C Shampoo

twinkl www.twinkl.co.uk
Copyright © 2010 twinkl Ltd

Never mind. Keep trying!

www.twinkl.co.uk
Copyright © 2010 twinkl Ltd

Yay! Correct!

www.twinkl.co.uk
Copyright © 2010 twinkl Ltd

How do you change a solid metal to a liquid?

A Heat it

B Cool it

C Do nothing

twinkl www.twinkl.co.uk
Copyright © 2010 twinkl Ltd

Never mind. Keep trying!

www.twinkl.co.uk
Copyright © 2010 twinkl Ltd

Yay! Correct!

www.twinkl.co.uk
Copyright © 2010 twinkl Ltd

Which is not a solid?

A Honey

B Sand

C Sugar

twinkl www.twinkl.co.uk
Copyright © 2010 twinkl Ltd

Never mind. Keep trying!

www.twinkl.co.uk
Copyright © 2010 twinkl Ltd

Yay! Correct!

www.twinkl.co.uk
Copyright © 2010 twinkl Ltd

My particles are packed tightly together. I have a fixed shape. What am I?

A A solid

B A liquid

C A gas

www.twinkl.co.uk
Copyright © 2010 twinkl Ltd

Never mind. Keep trying!

www.twinkl.co.uk
Copyright © 2010 twinkl Ltd

Yay! Correct!

www.twinkl.co.uk
Copyright © 2010 twinkl Ltd

My particles are loosely packed. I take the shape of a container. What am I?

A A solid

B A liquid

C A gas

www.twinkl.co.uk
Copyright © 2010 twinkl Ltd

Never mind. Keep trying!

www.twinkl.co.uk
Copyright © 2010 twinkl Ltd

Yay! Correct!

www.twinkl.co.uk
Copyright © 2010 twinkl Ltd

My particles are very far apart and can move quickly in all directions. What am I?

A A solid

B A liquid

C A gas

twinkl www.twinkl.co.uk
Copyright © 2010 twinkl Ltd

Never mind. Keep trying!

www.twinkl.co.uk
Copyright © 2010 twinkl Ltd

Yay! Correct!

www.twinkl.co.uk
Copyright © 2010 twinkl Ltd

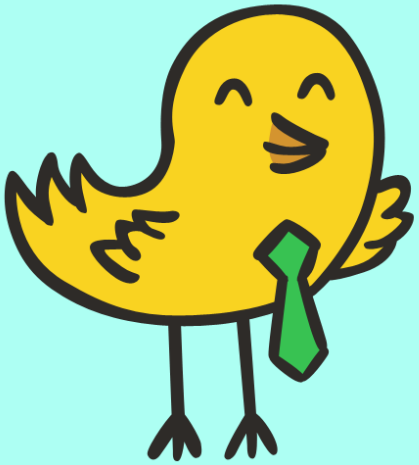

THE END

www.twinkl.co.uk
Copyright © 2010 twinkl Ltd