2 Times Table Maths Mastery Mat

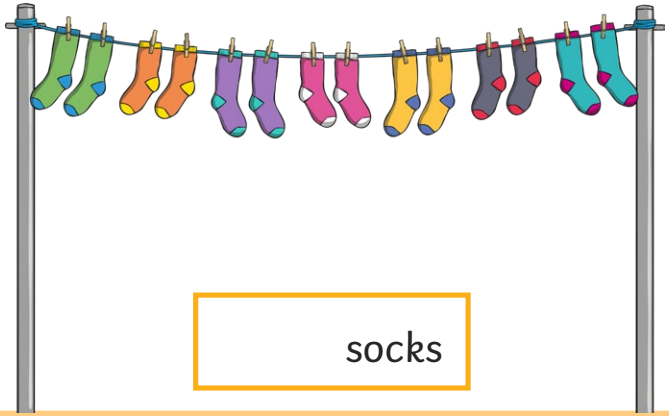

Count the pairs of socks in twos. How many are there altogether?

socks

A tomato plant grows 2cm a week. How many weeks does it take the plant to grow 24cm?

weeks

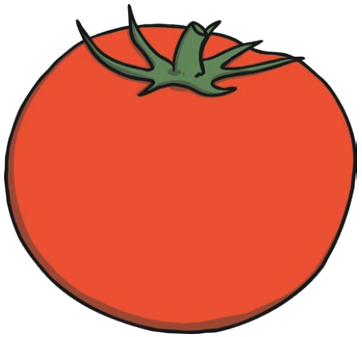

Complete the fact family.

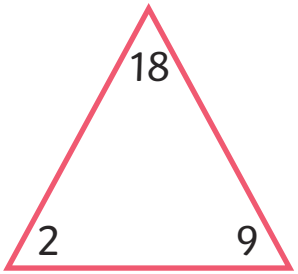

☐ × ☐ = ☐ ☐ ÷ ☐ = ☐

☐ × ☐ = ☐ ☐ ÷ ☐ = ☐

Circle the calculations that are correct.

3 × 2 = 6	12 ÷ 2 = 7
2 × 11 = 24	10 ÷ 5 = 2
2 × 4 = 8	20 ÷ 2 = 10

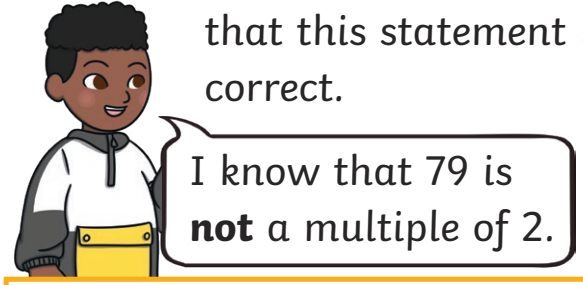

Explain how you know that this statement is correct.

Draw an array to match this calculation.

8 × 2 = ☐

visit twinkl.com

2 Times Table Maths Mastery Mat

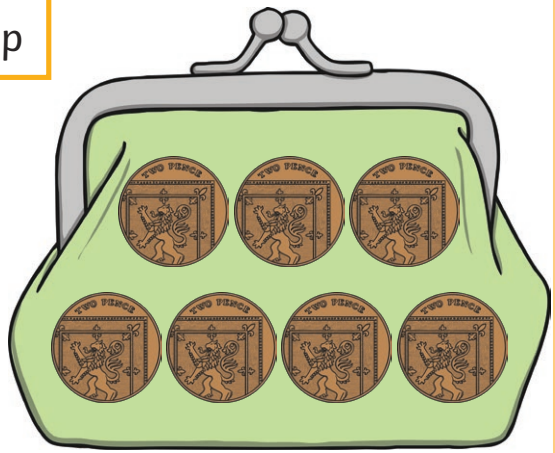

How much money is in the purse?

p

Complete the number statements by using a < , > or = symbol.

4 × 2 ☐ 2 + 2 + 2 + 2

6 × 2 ☐ 2 + 2 + 2 + 2

Draw a model to match the sentence.

There are 3 equal groups of 2.

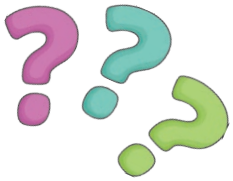

Fill in the missing boxes.

18 ÷ ☐ = 9

☐ × 2 = 22

☐ = 8 × 2

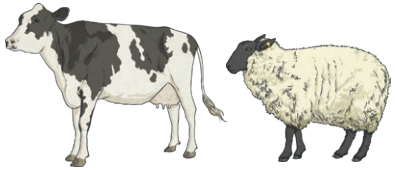

Solve this problem.

The farmer owns double the number of sheep compared to cows.

If the farmer has 24 sheep, how many cows does he own?

☐ cows

Complete the number sequences.

46		50	52		

	10	8			

visit twinkl.com