2 equal groups of _____

3 equal groups of _____

5 equal groups of _____

10 equal groups of _____