Yellow challenge

Class 4 is selling tickets for a play.

Tickets cost £5 per person.

56 tickets have been sold so far.

How much money has Class 4 collected?

Rosie buys 8 bunches of flowers. Each bunch has 17 flowers.

How many flowers does she have altogether?

Can you identify and explain the mistake in Stefan's work? Then, work out the correct answer.

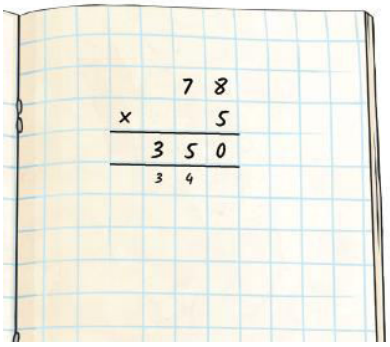

Which of these methods is the odd one out? Explain your reasoning.

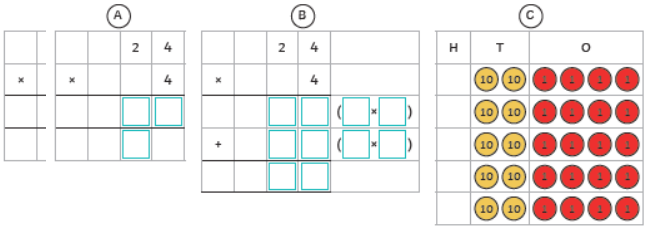

Class 4 is selling tickets for a play.

Tickets cost £5 per person.

56 tickets have been sold so far.

How much money has Class 4 collected?

Rosie buys 8 bunches of flowers. Each bunch has 17 flowers.

How many flowers does she have altogether?

Can you identify and explain the mistake in Stefan's work? Then, work out the correct answer.

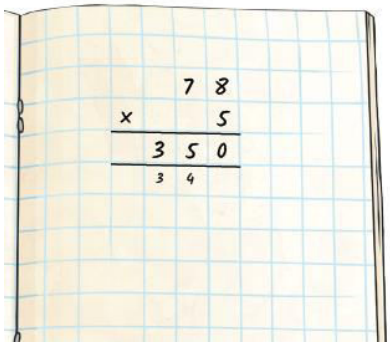

Which of these methods is the odd one out? Explain your reasoning.

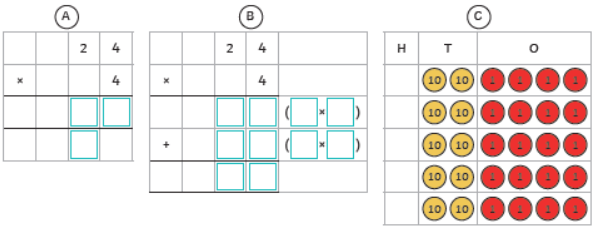

Yellow challenge