Hundredths as decimals

1 Complete the table.

Hundred square	Words	Fraction	Decimal
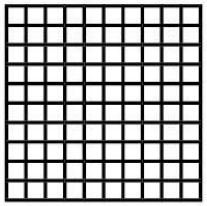	thirty-six hundredths		
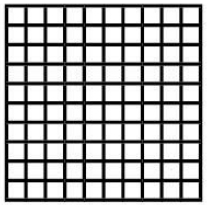		$\frac{82}{100}$	

© White Rose Maths 2019

1

Hundred square	Words	Fraction	Decimal
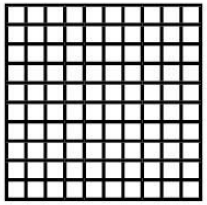			0.27
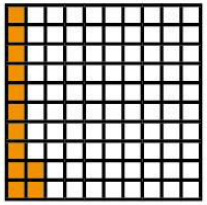			
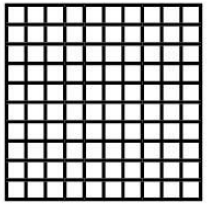	seven tenths		
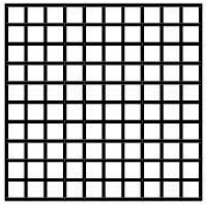			0.3

© White Rose Maths 2019

2 Draw decimal place value counters to represent the numbers.

a) 0.03

b) 0.6

c) 0.63

d) 0.36

© White Rose Maths 2019

3

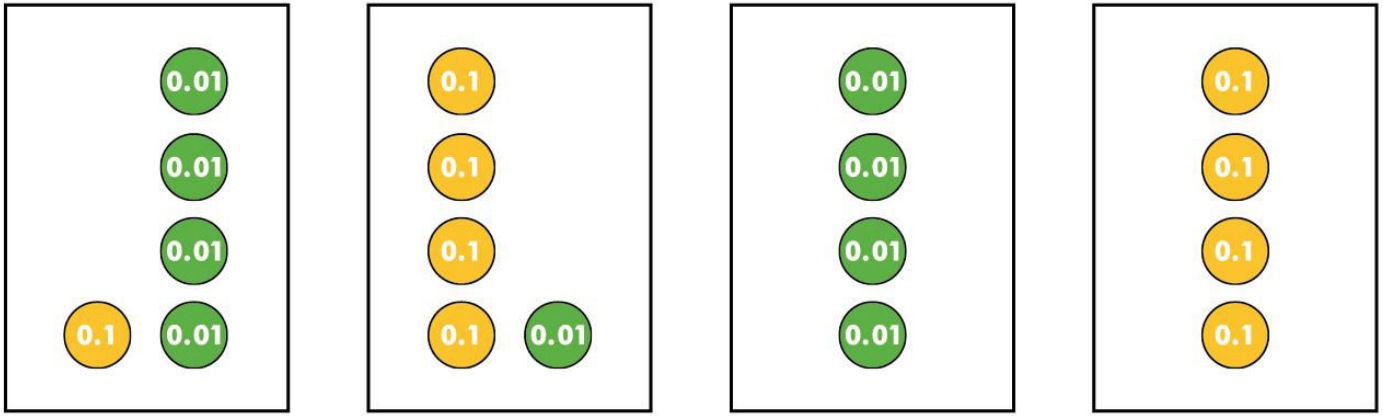

The counters represent tenths and hundredths.

a) Match the decimals to the groups of counters.

0.04	0.4	0.14	0.41

b) Write each decimal as a fraction.

0.04 = ☐ 0.4 = ☐ 0.14 = ☐ 0.41 = ☐

© White Rose Maths 2019

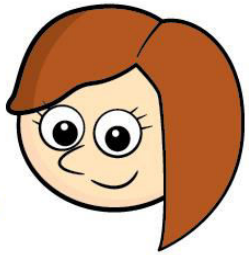

4

3 hundreds is the same as $\frac{3}{100}$

Is Rosie correct? _____

Explain your answer.

_____

_____

© White Rose Maths 2019

5 Match the decimals to the descriptions.

Some of the numbers can be described in two ways.

1.3	one tenth and three hundredths
	thirty hundredths
0.03	one and three tenths
	thirteen tenths
0.3	thirteen hundredths
	three tenths
0.13	three hundredths

© White Rose Maths 2019

6

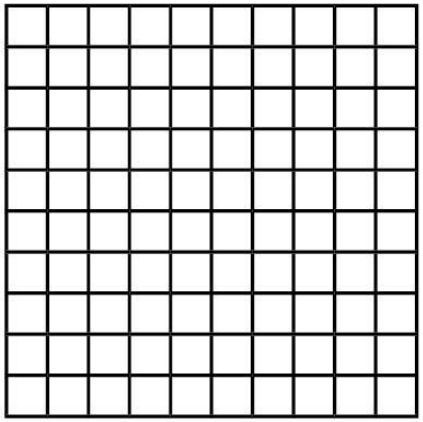

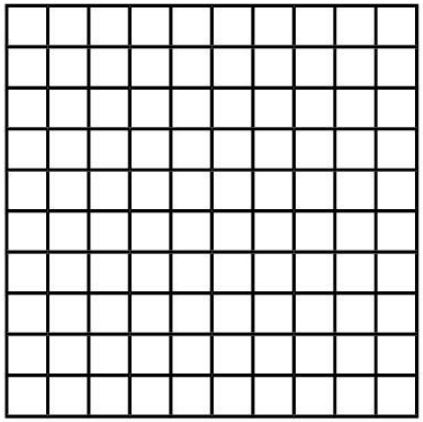

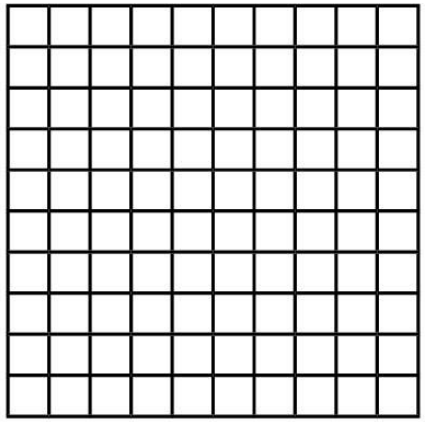

Shade the hundred squares to represent 12 hundredths in three different ways.

Compare answers with a partner.

What is the same? What is different?

© White Rose Maths 2019

7

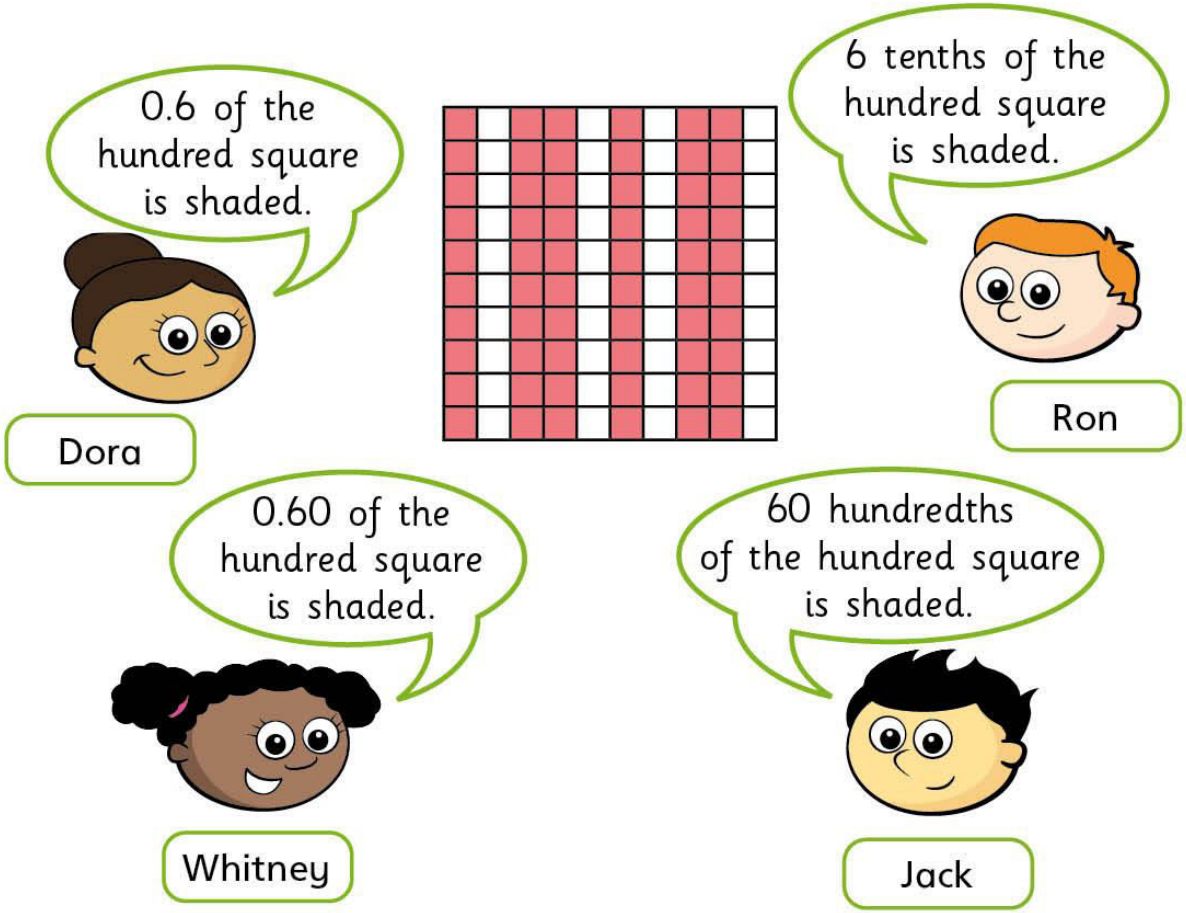

Who do you agree with? _____

Explain why.

© White Rose Maths 2019