Wednesday Yellow Challenge

Complete the part-whole models.

a)

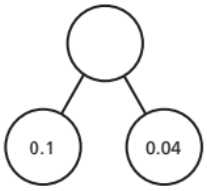

b)

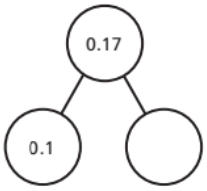

© White Rose Mat

c)

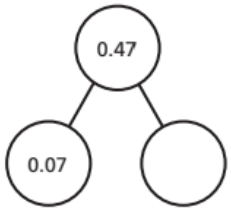

e)

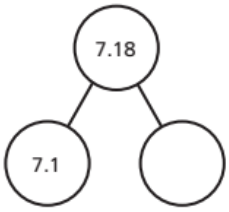

d)

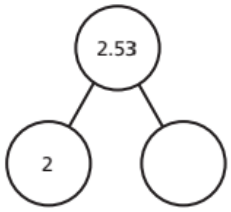

f)

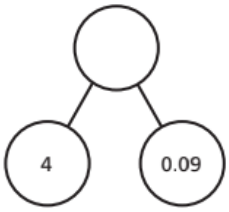

c)

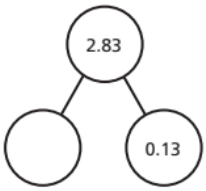

d)

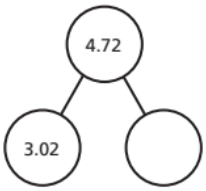

Complete the se

a) 2 tenths can

b) 7 tenths can

c) 7 tenths and hundredths.

d) ☐ tenths c 26 hundredth...

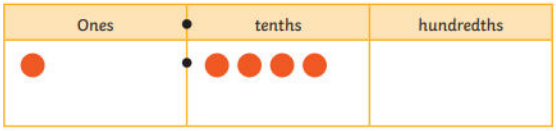

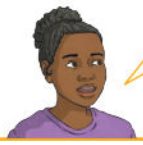

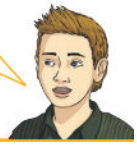

Who is right? Who is wrong? Explain why.

1.04 is the number represented.

Zoe

1.4 is the number represented.

Vinnie

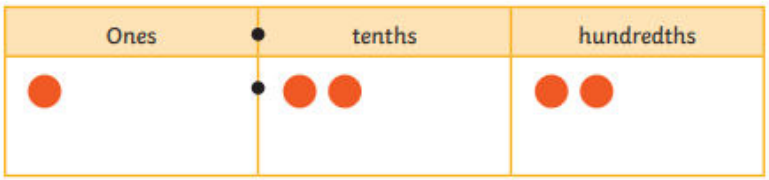

Silas has been using 5 counters on his place value grid to make a number.

a) What number has he made? _____

b) If Silas moved 1 of his counters around into different columns on the place value grid, what new numbers could he make? Draw and use place value grids to help you find as many possibilities as you can.