White Rose Maths

Year 5 - Autumn - Block 1

Place Value

Dora has made five numbers, using the digits 1, 2, 3, 4

She has changed each number into a letter.

Her numbers are

aabcd
acdbc
dcaba
cdadc
bdaab

Here are three clues to work out her numbers:

- The first number in her list is the greatest number.
- The digits in the fourth number total 12
- The third number in the list is the smallest number.

© White Rose Maths 2019

Tommy says he can order the following numbers by only looking at the first three digits.

12,516	12,832
12,679	
12,538	12,794

Is he correct?

Explain your answer.

© White Rose Maths 2019

Solve

CCCL + CL =

How many calculations, using Roman Numerals, can you write to get the same total?

© White Rose Maths 2019

Here is part of a Roman Numerals hundred square.

Complete the missing values.

XLIV	XLV		XLVII
		LVI	LVII
LXIV		LXVI	LXVII

What patterns do you notice?

© White Rose Maths 2019

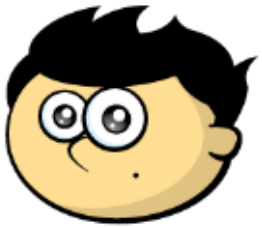

My number rounded to the nearest 10 is 1,150
Rounded to the nearest 100 it is 1,200
Rounded to the nearest 1,000 it is 1,000

Jack

What could Jack's number be?

Can you find all of the possibilities?

© White Rose Maths 2019

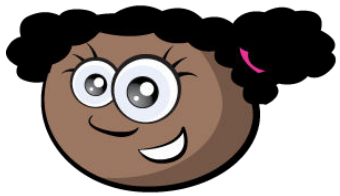

2,567 to the nearest 100 is 2,500

Whitney

Do you agree with Whitney?

Explain why.

© White Rose Maths 2019

Teddy

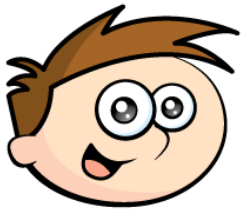

4,725 to the nearest 1,000 is 5,025

Explain the mistake Teddy has made.

© White Rose Maths 2019

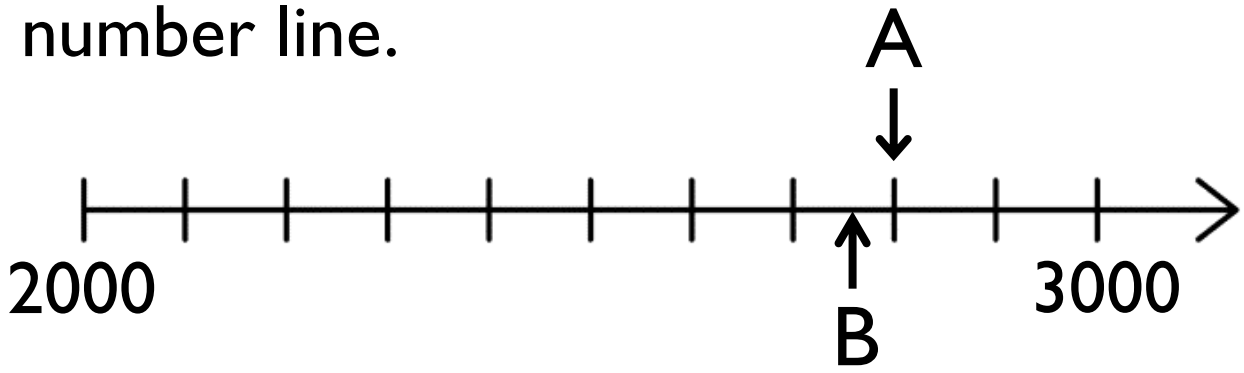

Here is a number line.

What is the value of A?

B is 40 less than A.
What is the value of B?

C is 500 less than B.
Add C to the number line.

© White Rose Maths 2019

Here are three ways of partitioning 27,650

27 thousands and 650 ones
27 thousands, 5 hundreds and 150 ones
27 thousands and 65 tens

Write three more ways.

© White Rose Maths 2019

Rosie counts forwards and backwards in 10s from 317

Circle the numbers Rosie will count.

427	997	–7
1,666	3,210	5,627
–23	7	–3

Explain why Rosie will not say the other numbers.

© White Rose Maths 2019

Place the digits cards 0 to 9 face down and select five of them.

Make the greatest number possible and the smallest number possible.

How do you know which is the greatest or smallest?

0	1	2	3	4	5	6	7	8	9

© White Rose Maths 2019

Using the digit cards 0 to 9, create three different 5-digit numbers that fit the following clues:

- The digit in the hundreds column and the ones column have a difference of 2
- The digit in the hundreds column and the ten thousands column has a difference of 2
- The sum of all the digits totals 19

0	1	2	3	4	5	6	7	8	9

© White Rose Maths 2019

Round 59,996 to the nearest 1,000
Round 59,996 to the nearest 10,000

What do you notice about the answers?

Can you think of three more numbers where the same thing could happen?

© White Rose Maths 2019

Two 5-digit numbers have a difference of five.

When they are both rounded to the nearest thousand, the difference is 1,000

What could the numbers be?

© White Rose Maths 2019

Describe the value of the digit 7 in each of the following numbers.

How do you know?

407,338

700,491

25,571

© White Rose Maths 2019

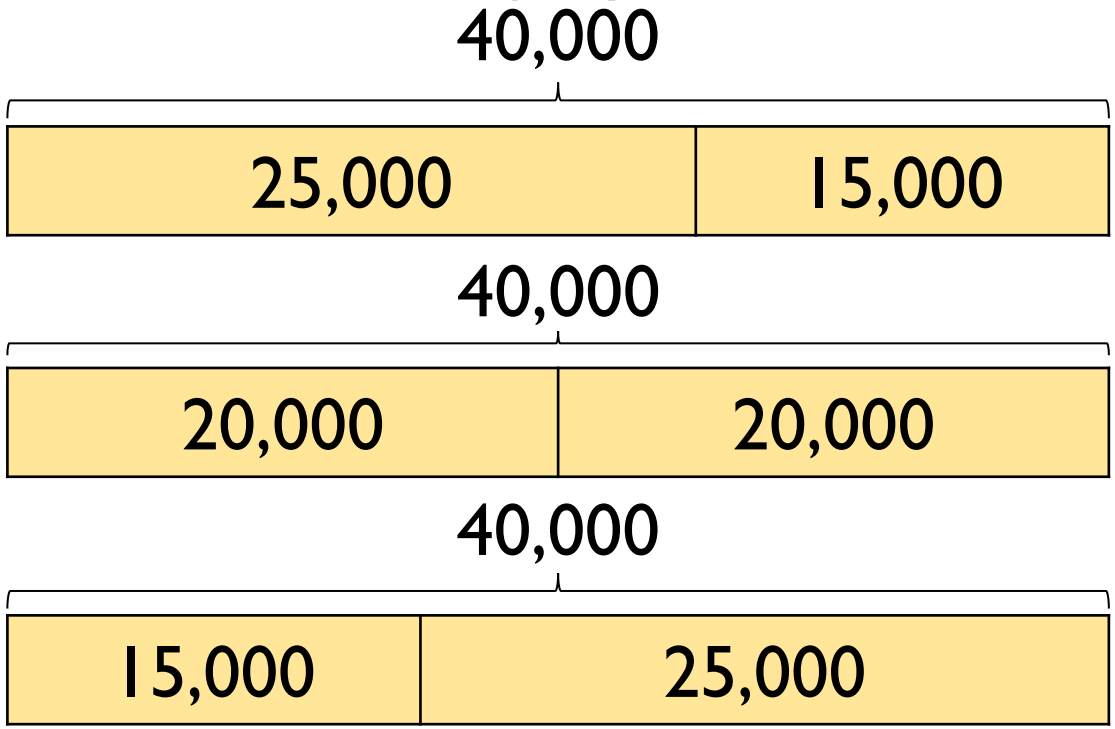

The bar models are showing a pattern.

Draw the next three.

Create your own pattern of bar models for a partner to continue.

© White Rose Maths 2019

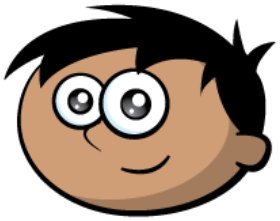

Amir writes the first five numbers of a sequence.

They are:

3,666, 4,666, 5,666, 6,666, 7,666

The 10th term will be 15,322 because I will double the 5th term.

Amir

Is he correct?
Explain why.

© White Rose Maths 2019

I am counting up in 10s from 184
I will include 224

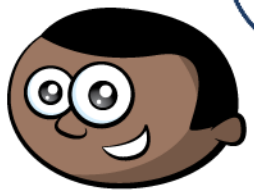

Mo

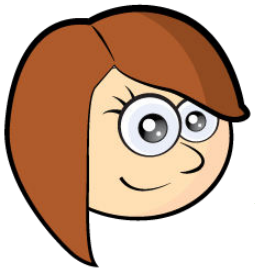

Rosie

I am counting up in 100s from 604
I will include 1,040

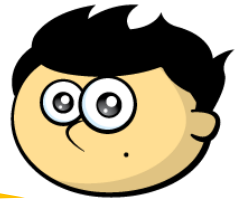

Jack

I am counting up in 1,000s from 13
I will include 130,000

Who has made a mistake?
Identify anyone who has made a mistake and explain how you know.

© White Rose Maths 2019

The missing number is an odd number.

When rounded to the nearest 10,000 it is 440,000

The sum of the digits is 23

475,000	?	407,500

Greatest Smallest

What could the number be?

Can you find three possibilities?

© White Rose Maths 2019

Here are four number cards.

42,350	56,995	43,385	56,963

Four children take one each and say a clue.

My number is 57,000 when rounded to the nearest 100

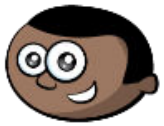

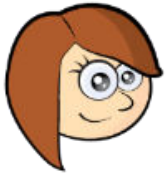

My number has exactly three hundreds in it

My number is 43,000 when rounded to the nearest thousand

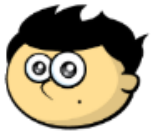

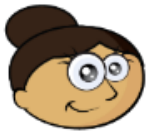

My number is exactly 100 less then 57,063

Which card did each child have?

© White Rose Maths 2019

The difference between two 3-digit numbers is two.

When each number is rounded to the nearest 1,000 the difference between them is 1,000

What could the two numbers be?

© White Rose Maths 2019

When the difference between A and B is rounded to the nearest 100, the answer is 700

When the difference between B and C is rounded to the nearest 100, the answer is 400

A, B and C are not multiples of 10

What could A, B and C be?

© White Rose Maths 2019

True or False?

- The temperature outside is -5 degrees, the temperature inside is 25 degrees.
  The difference is 20 degrees.

- Four less than negative six is negative two.

- 15 more than -2 is 13

Explain how you know each statement is true or false.

© White Rose Maths 2019

Put these statements in order so that the answers are from smallest to greatest.

- The difference between -24 and -76
- The even number that is less than -18 but greater than -22
- The number that is half way between 40 and -50
- The difference between -6 and 7

© White Rose Maths 2019